Pour chaque diapositive suivante, identifier la texture des roches magmatiques proposées et si possible leur nom et les minéraux permettant leur détermination

	Texture (ou Pétrofabrique) Grenue-microlithique-vitreux	NOM (si possible) Minéraux
A	GRENUE	(1) quartz + (2) orthose + (3) biotite => granite
B		
C		
D	• VITREUSE	OBSIDIENNE
E	•	•
F	•	•
G	•	

Etc….

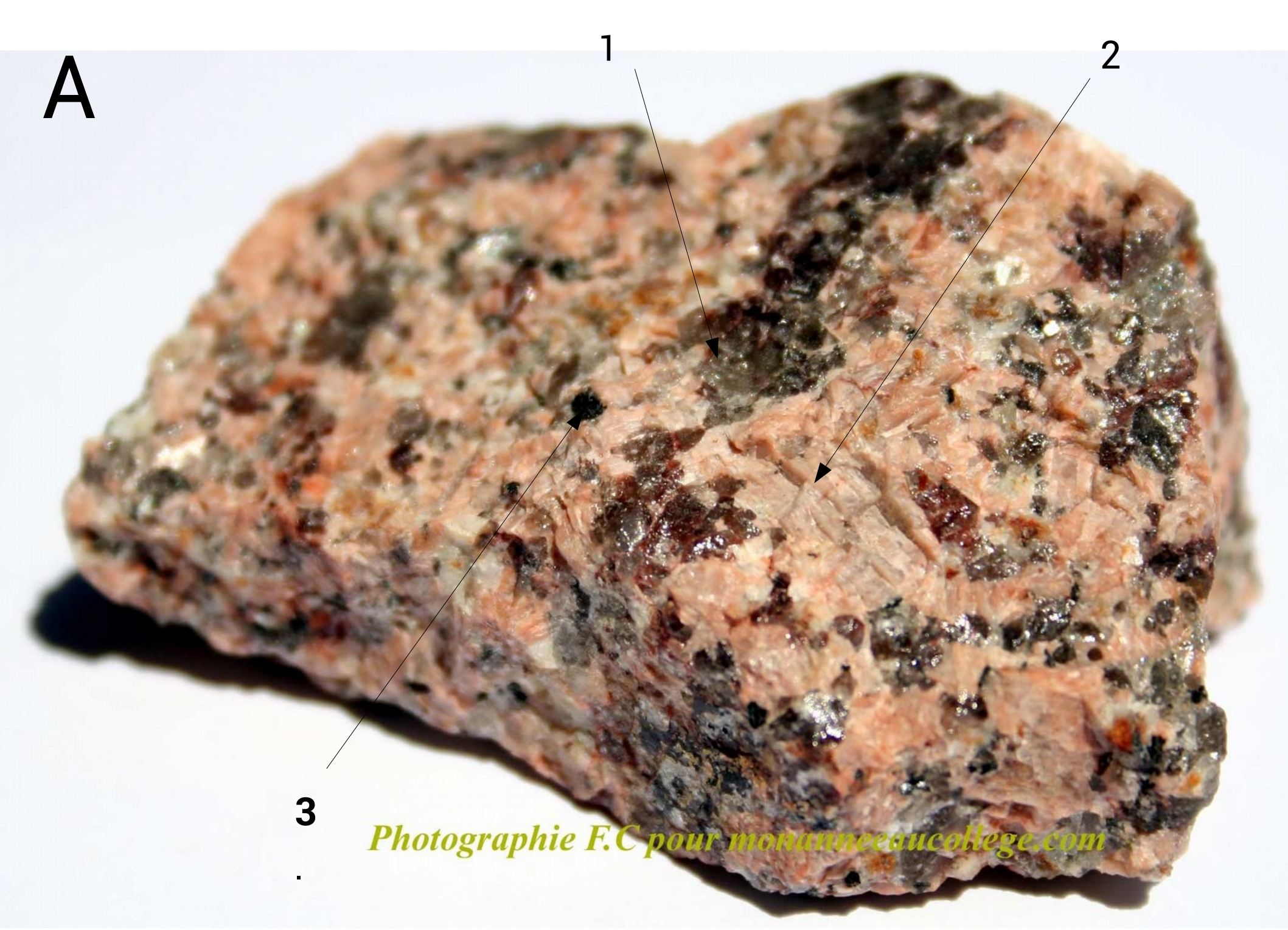
A
1
2
3
Photographie F.C pour monanneeaucollege.com

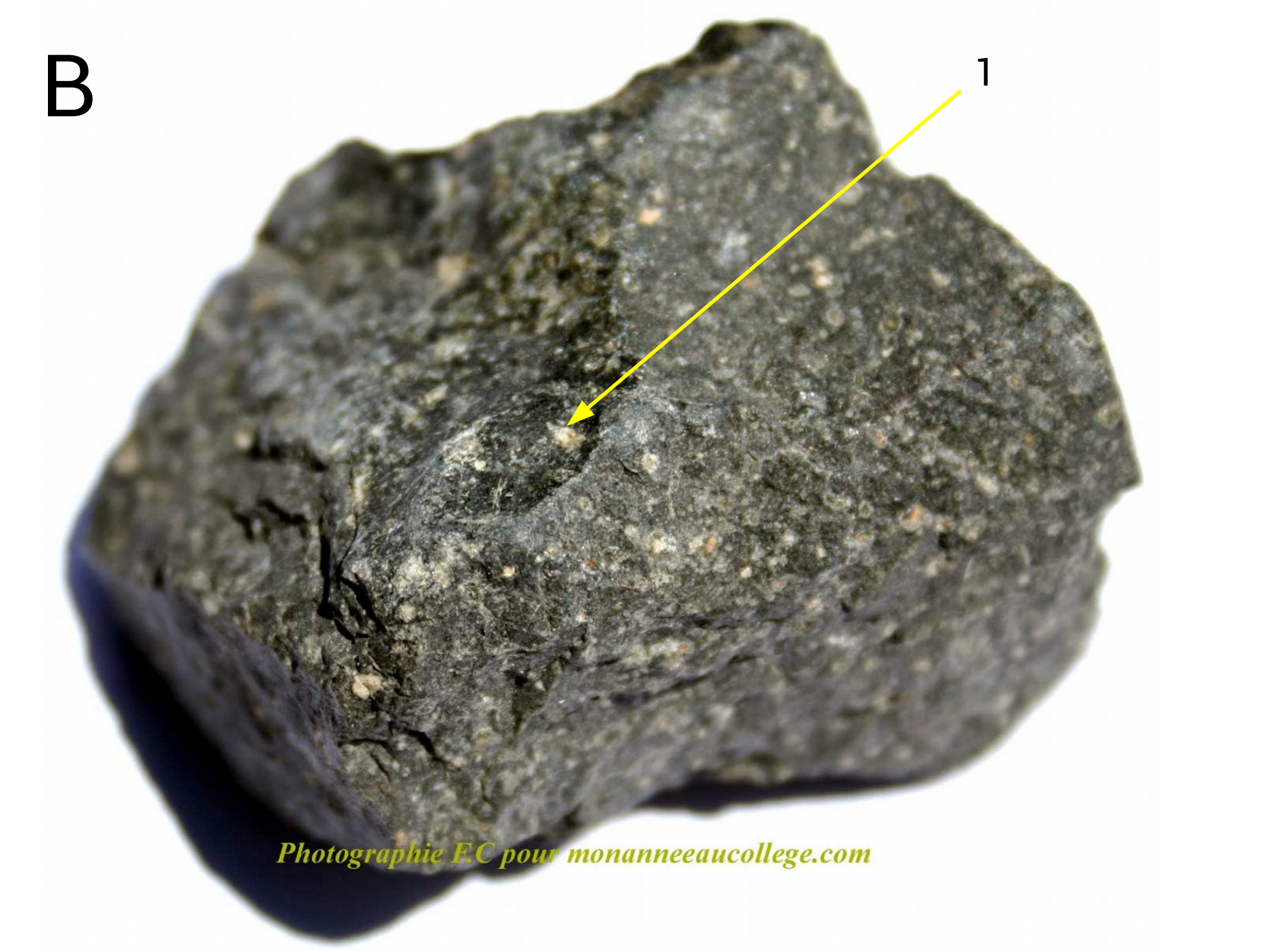
B
1
Photographie F.C pour monanneeaucollege.com

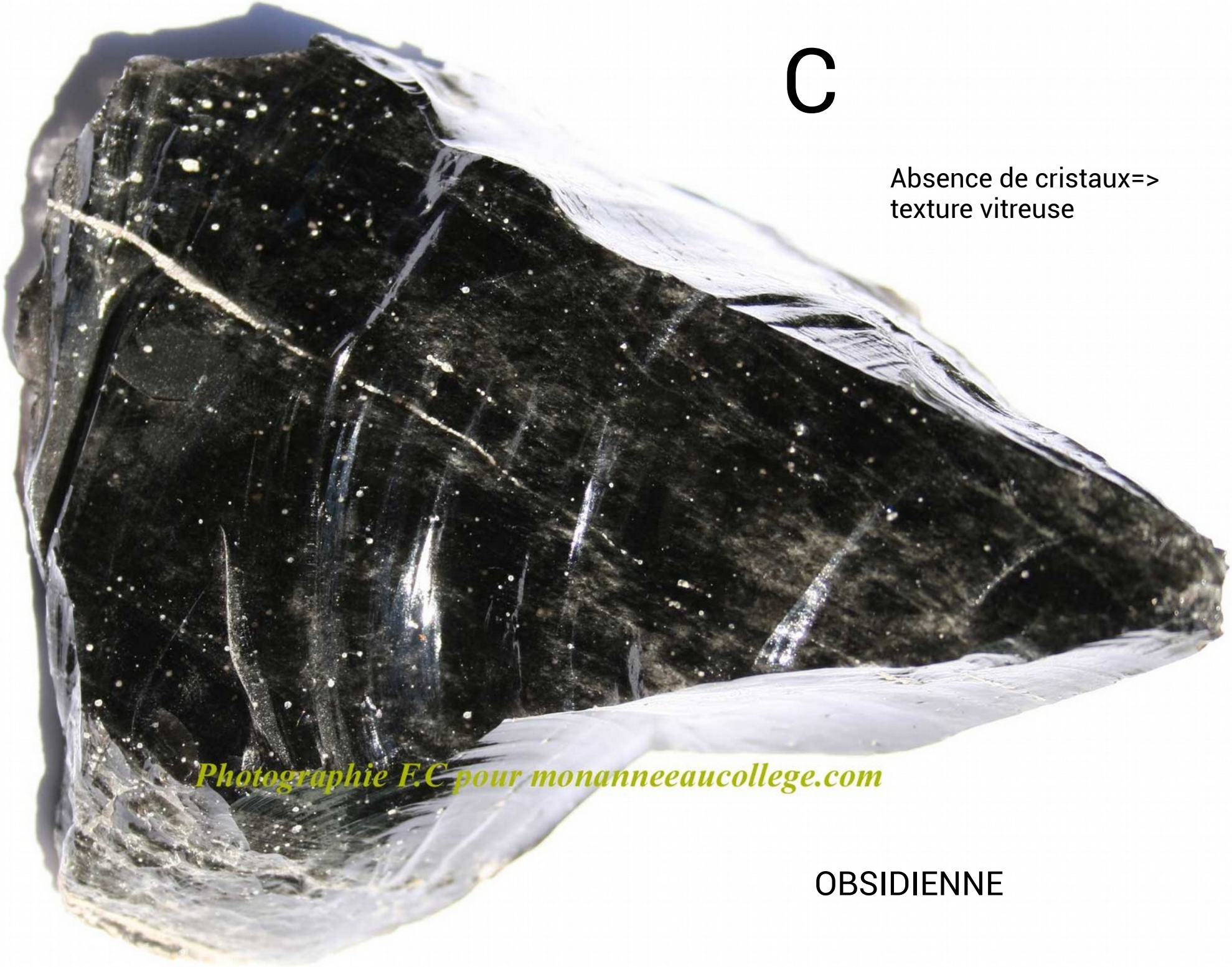

C

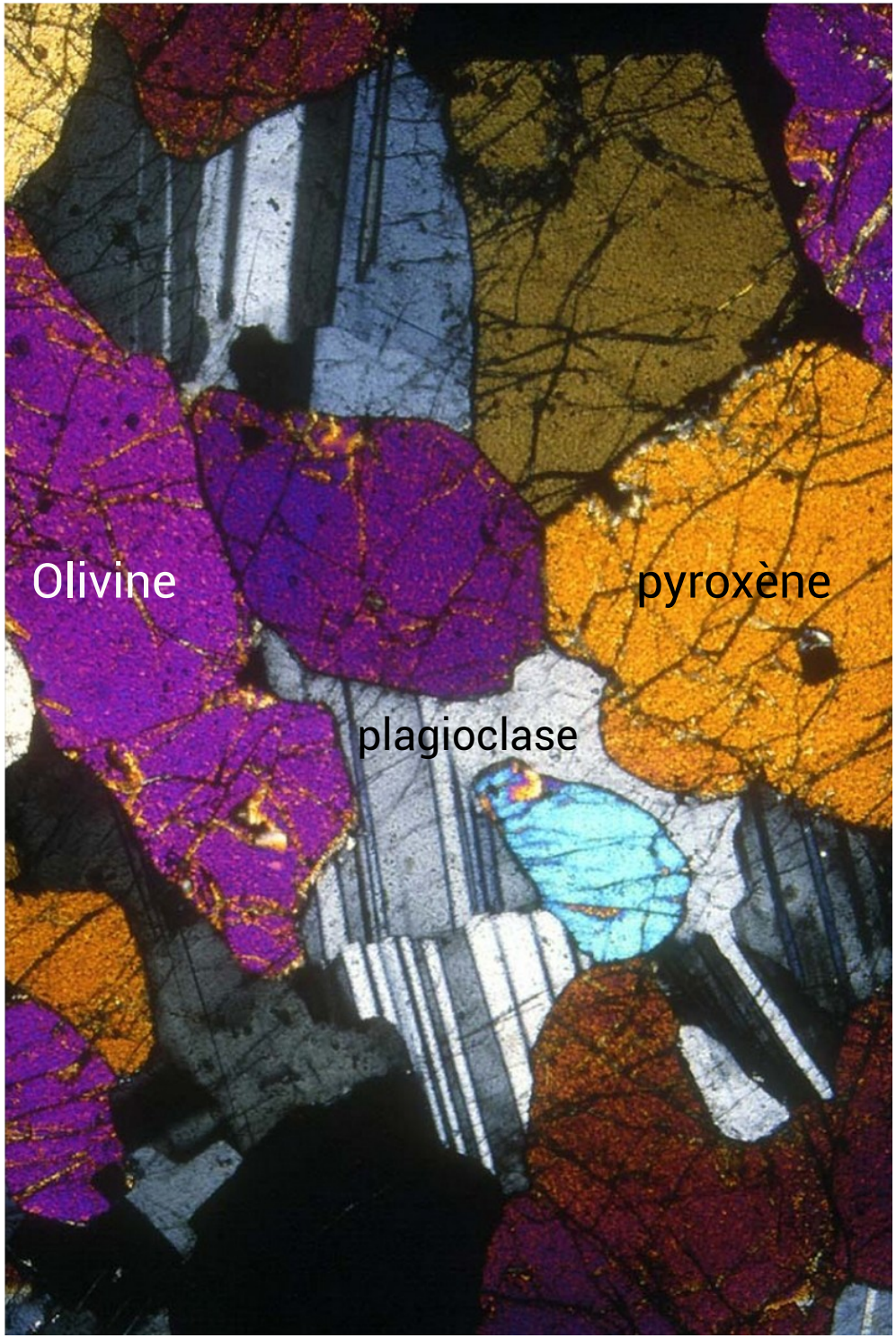

Absence de cristaux=>
texture vitreuse

OBSIDIENNE

Olivine
pyroxène
plagioclase

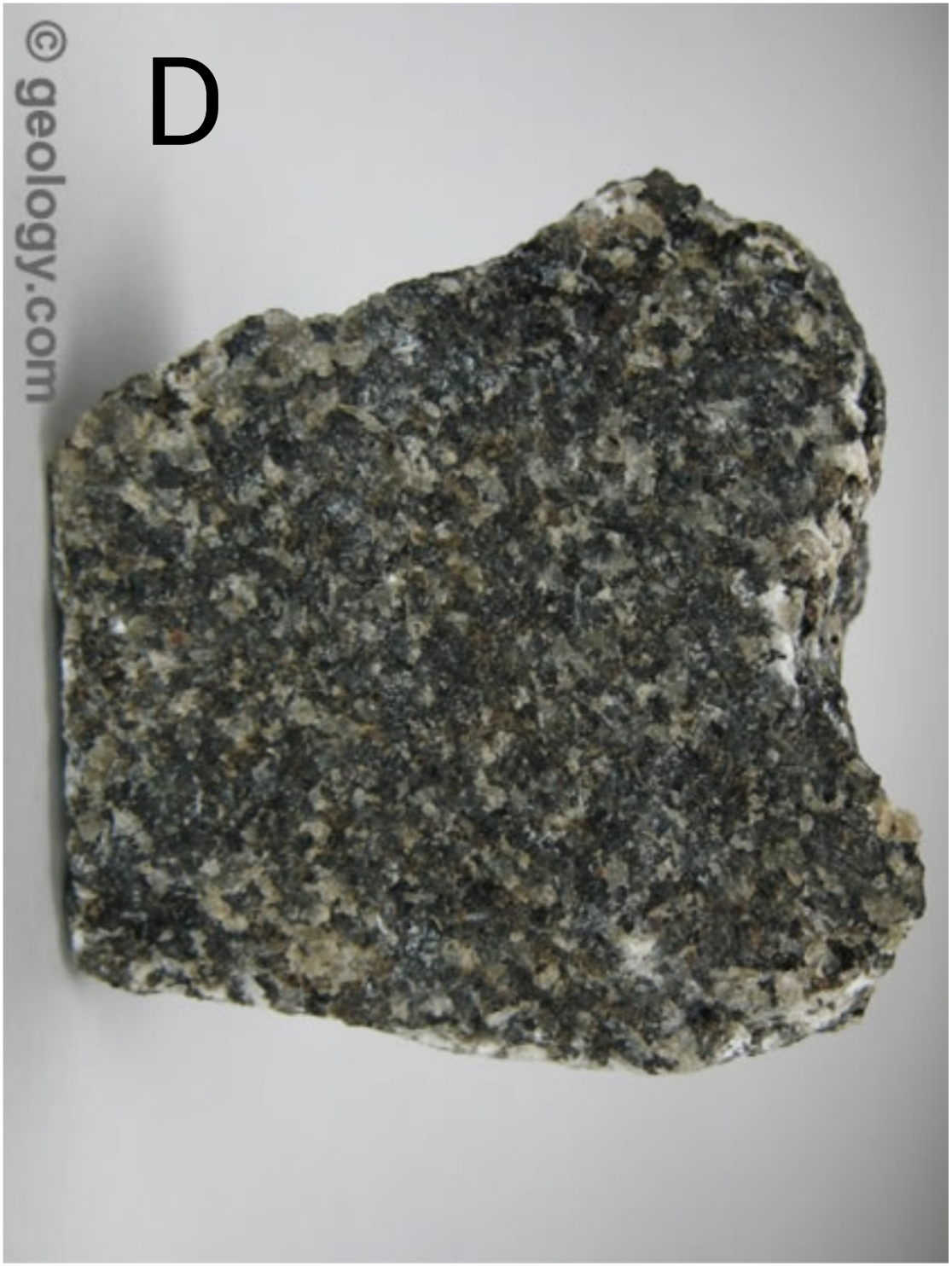

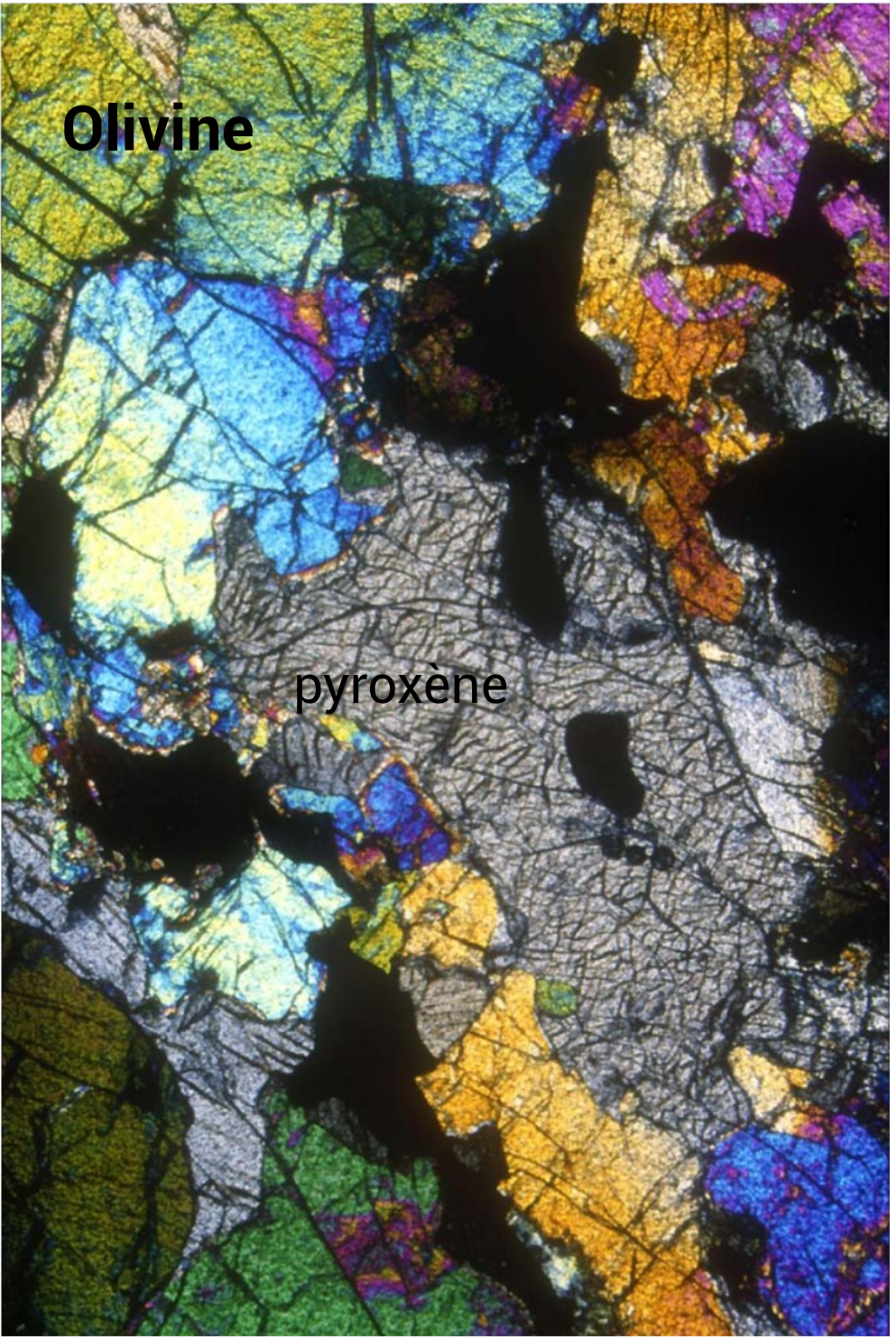

D
© geology.com

Olivine
pyroxène

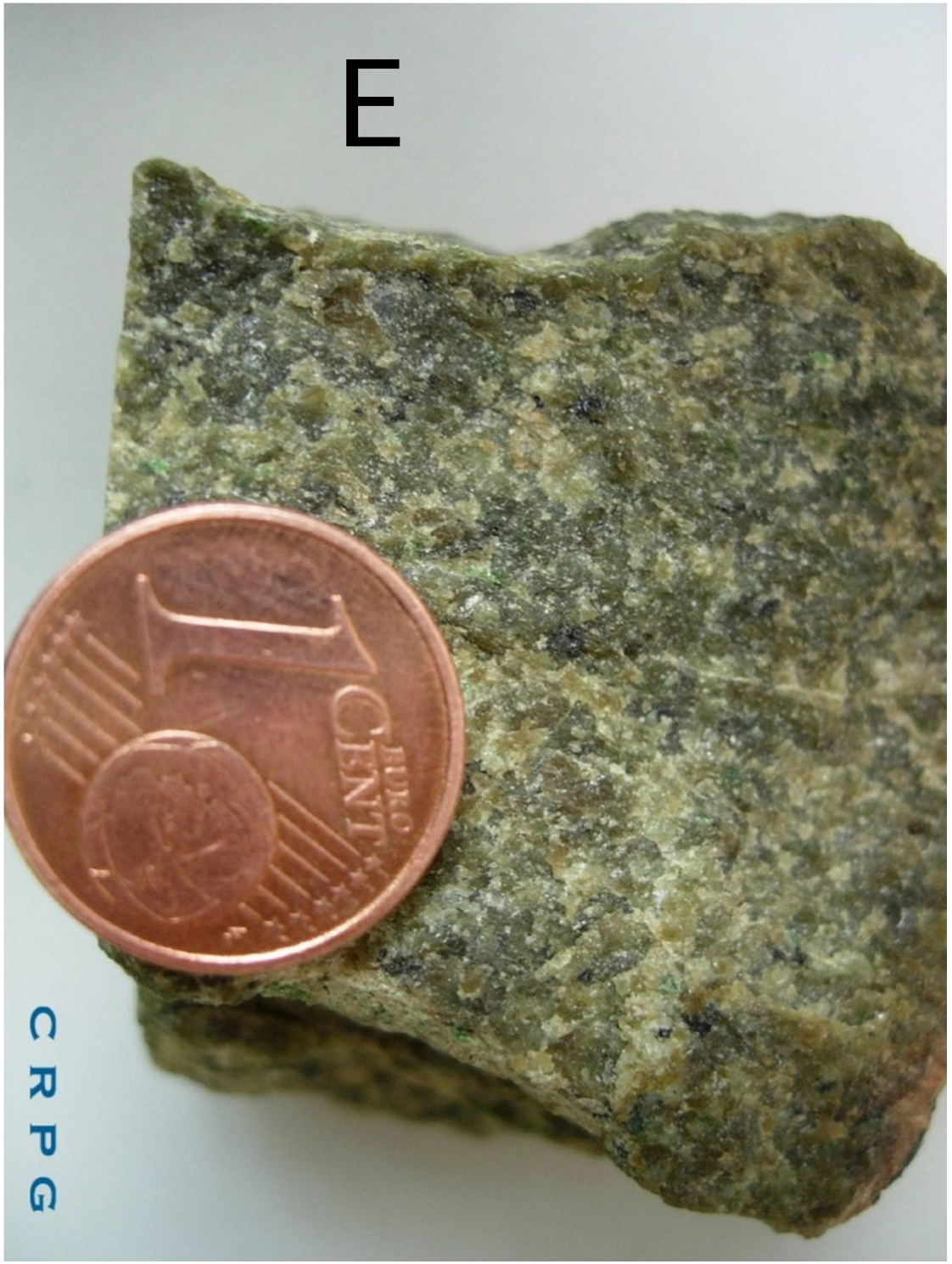
E
5
EURO CENT
CRPG

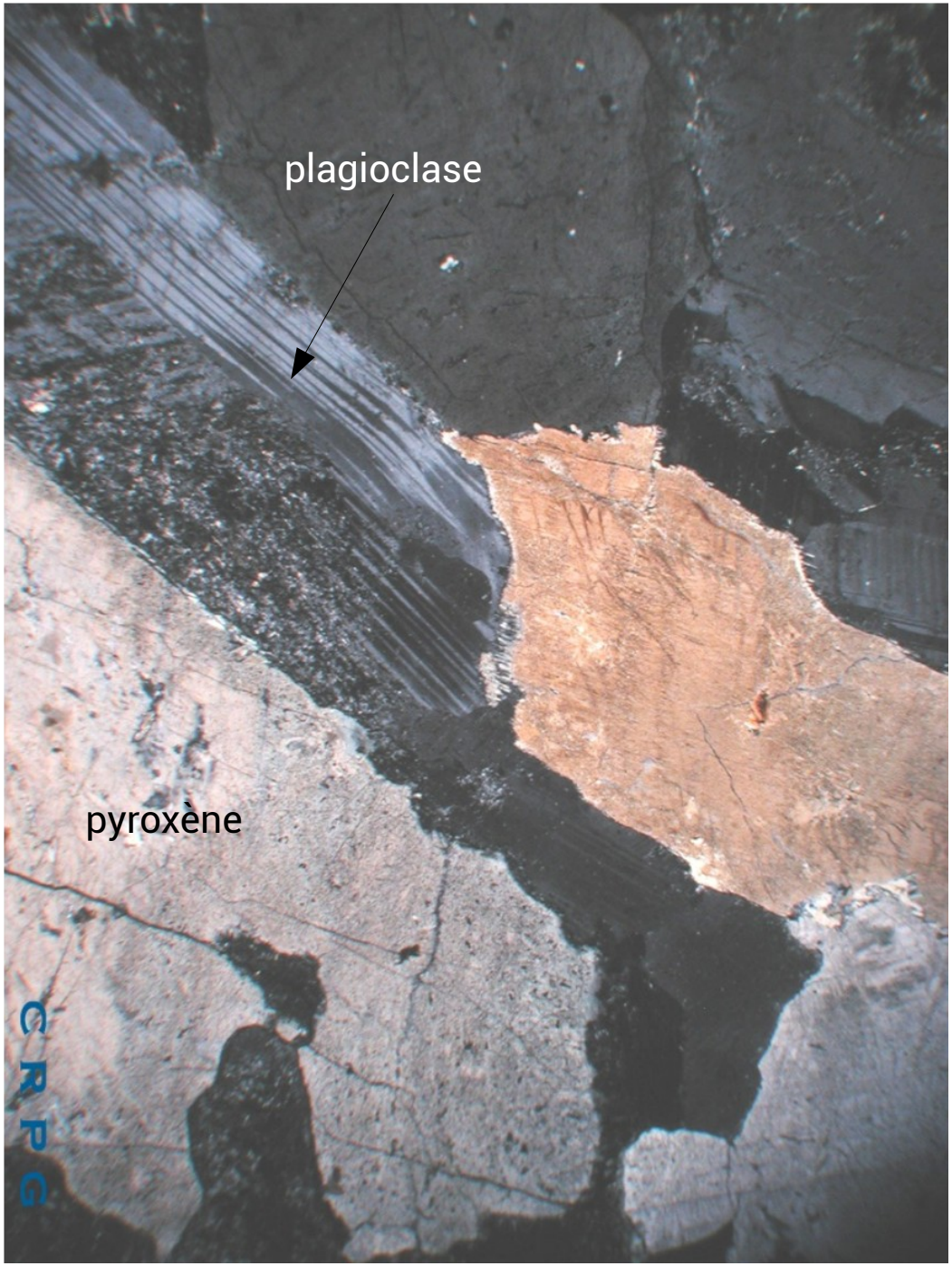
plagioclase
pyroxène
CRPG

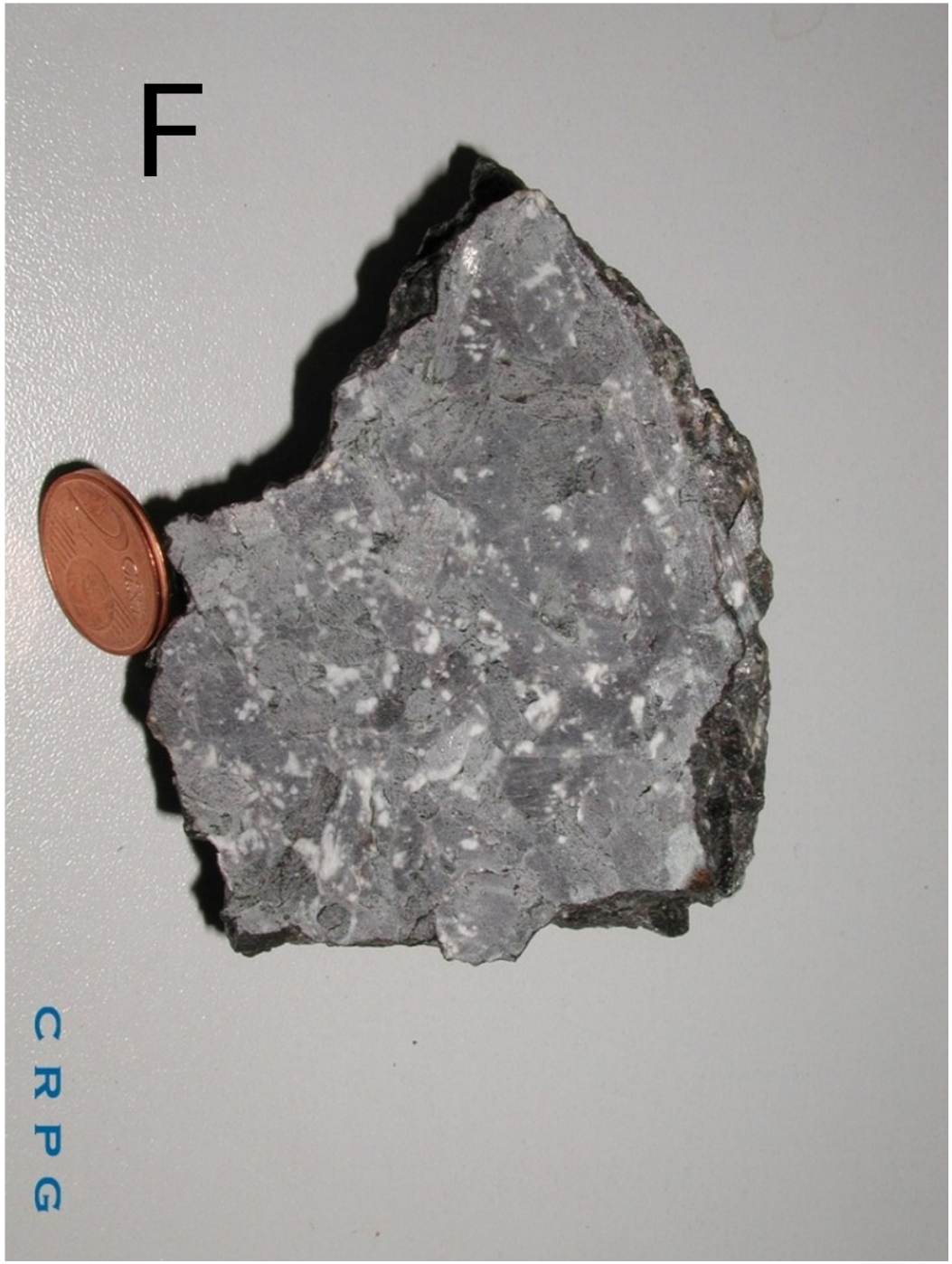
F
CRPG

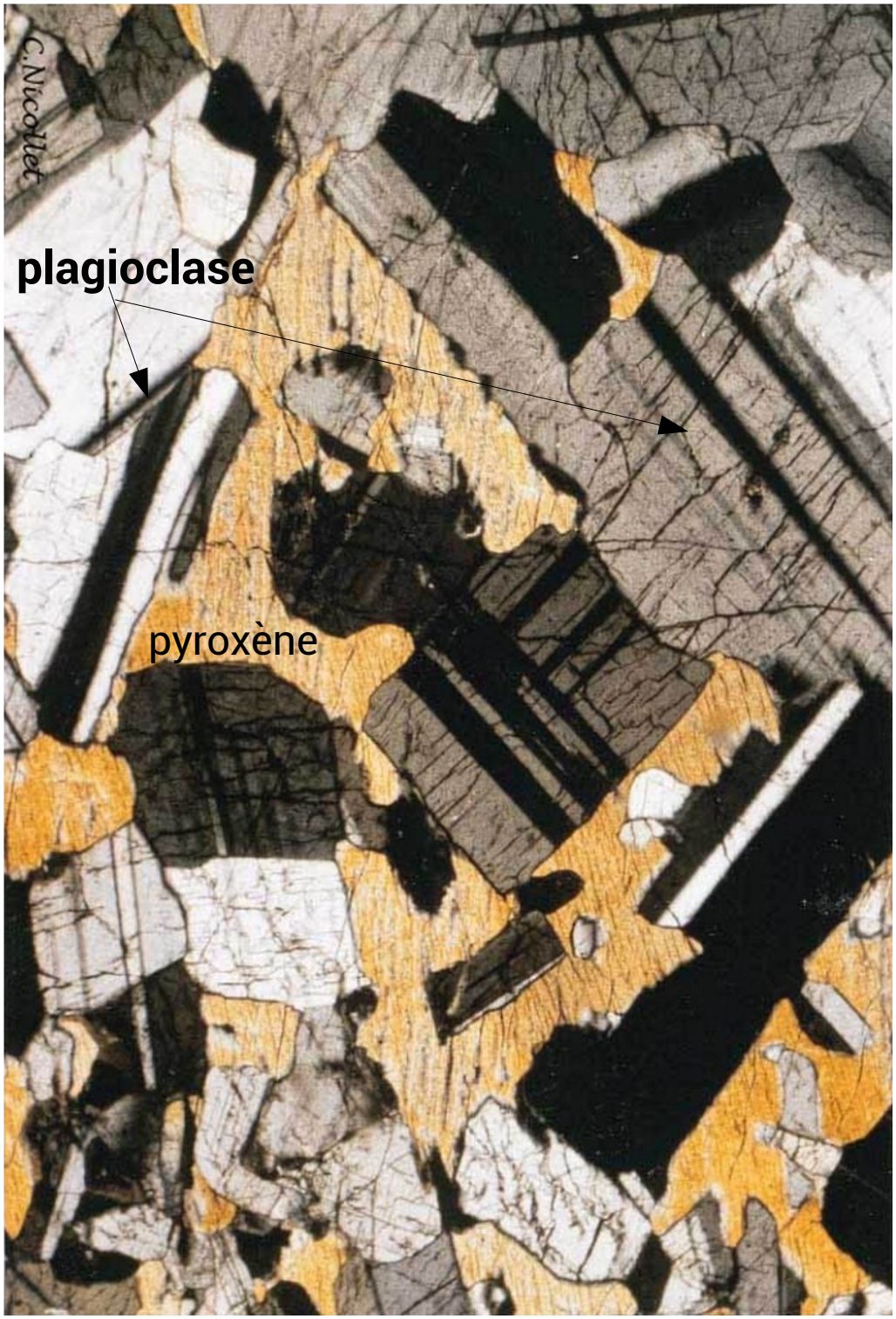
C.Nicollet
plagioclase
pyroxène

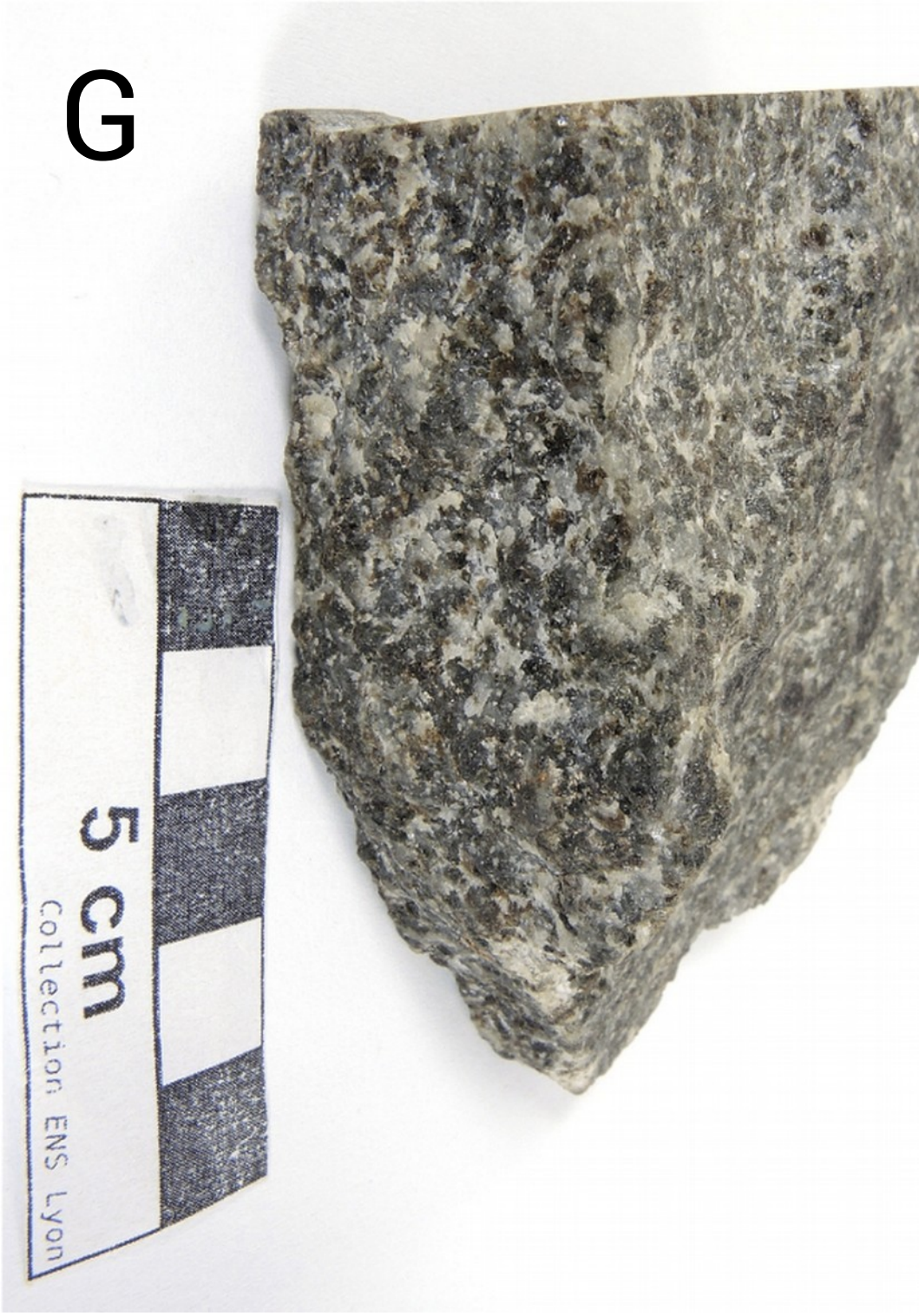
G
5 cm
Collection ENS Lyon

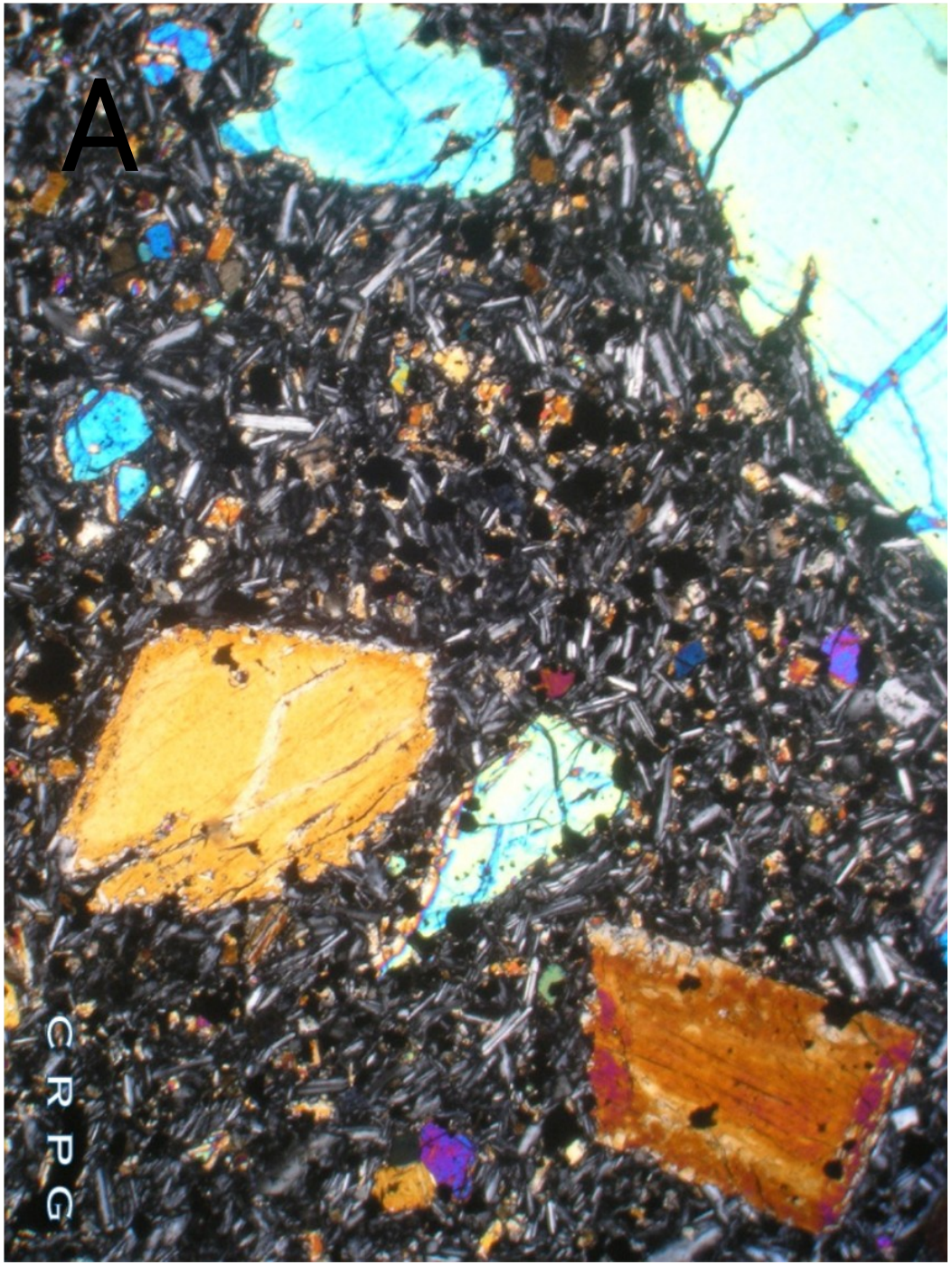
A
CRPG

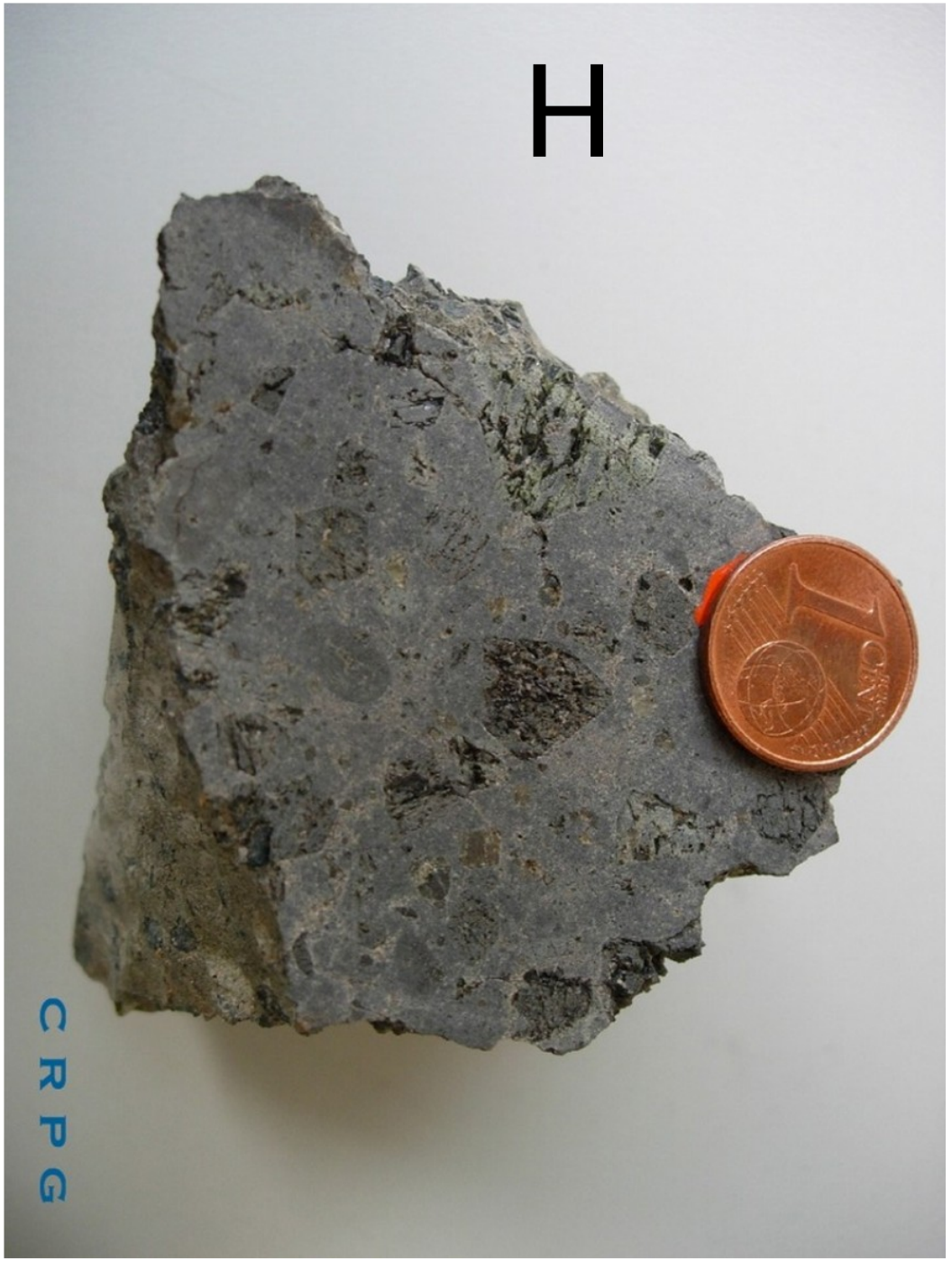
H
CRPG

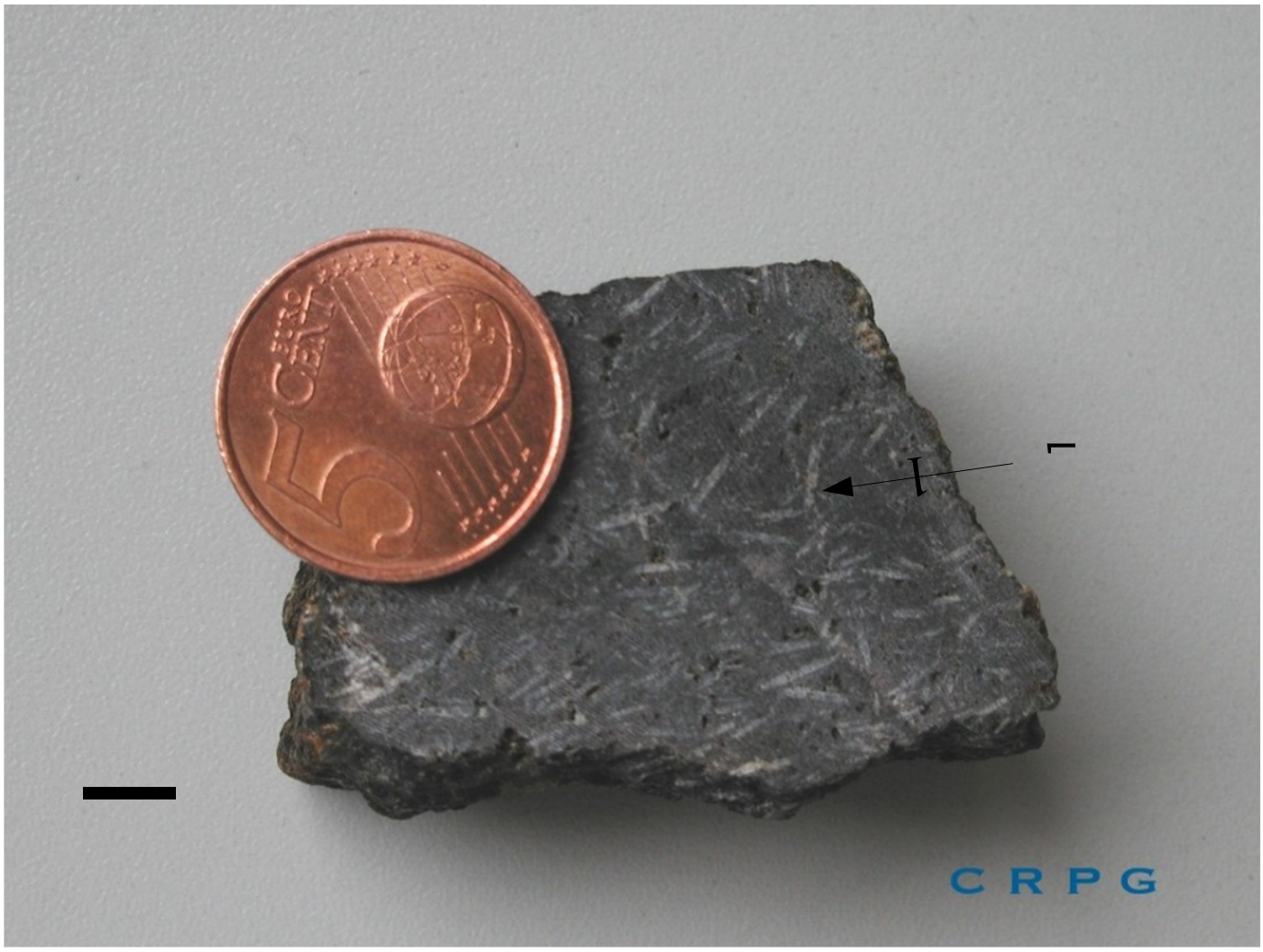
CRPG

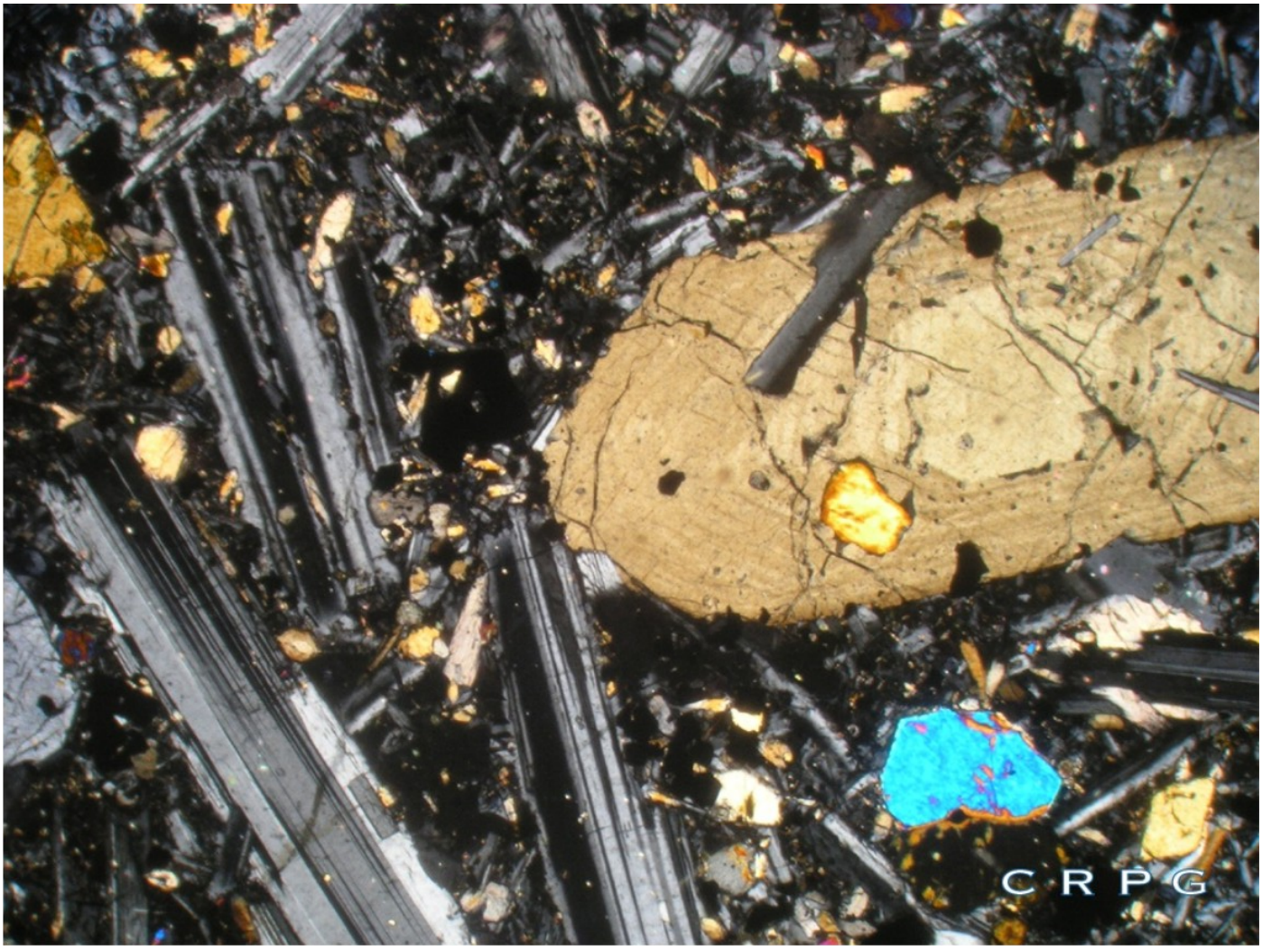
CRPG

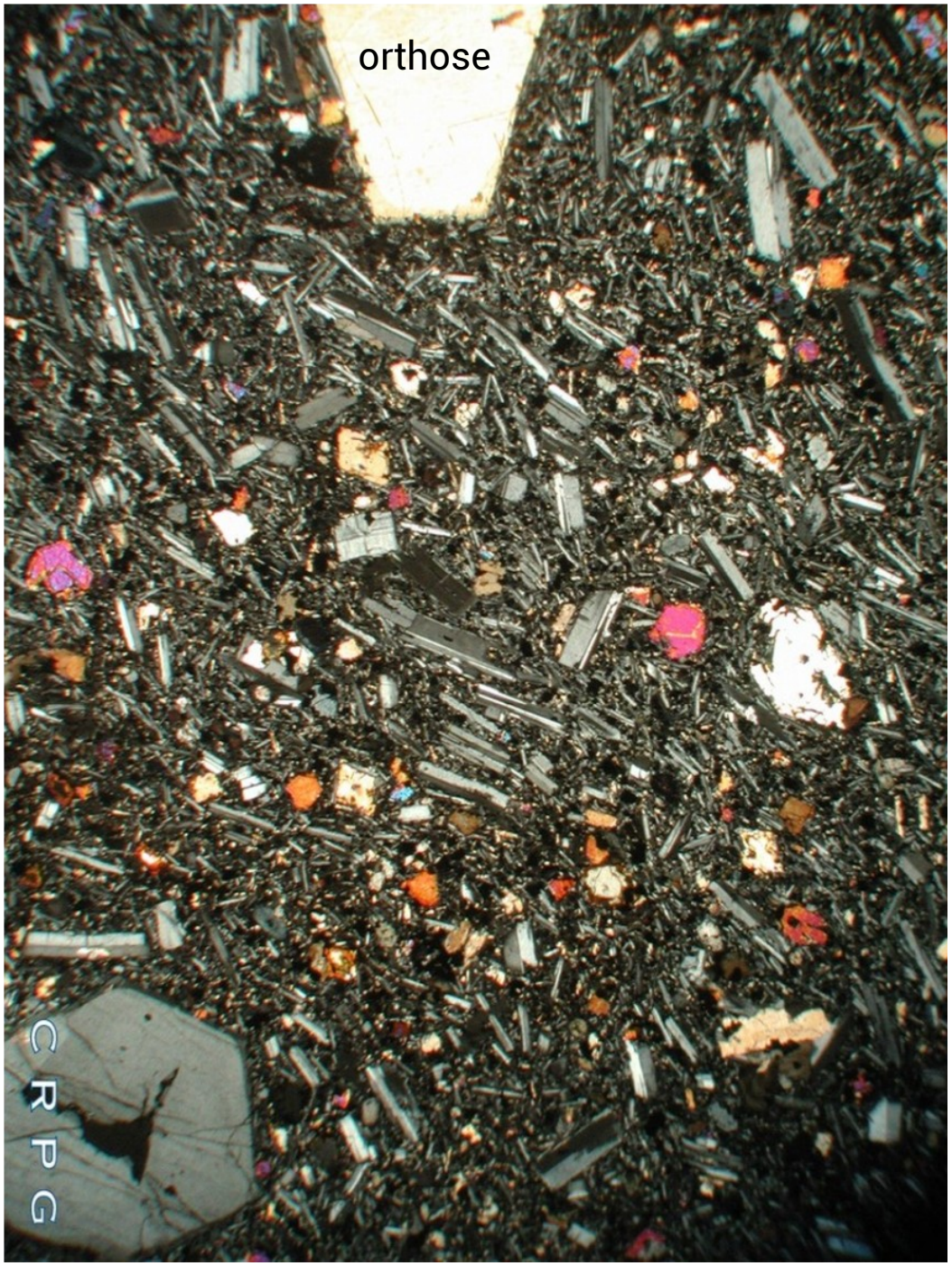
orthose
CRPG

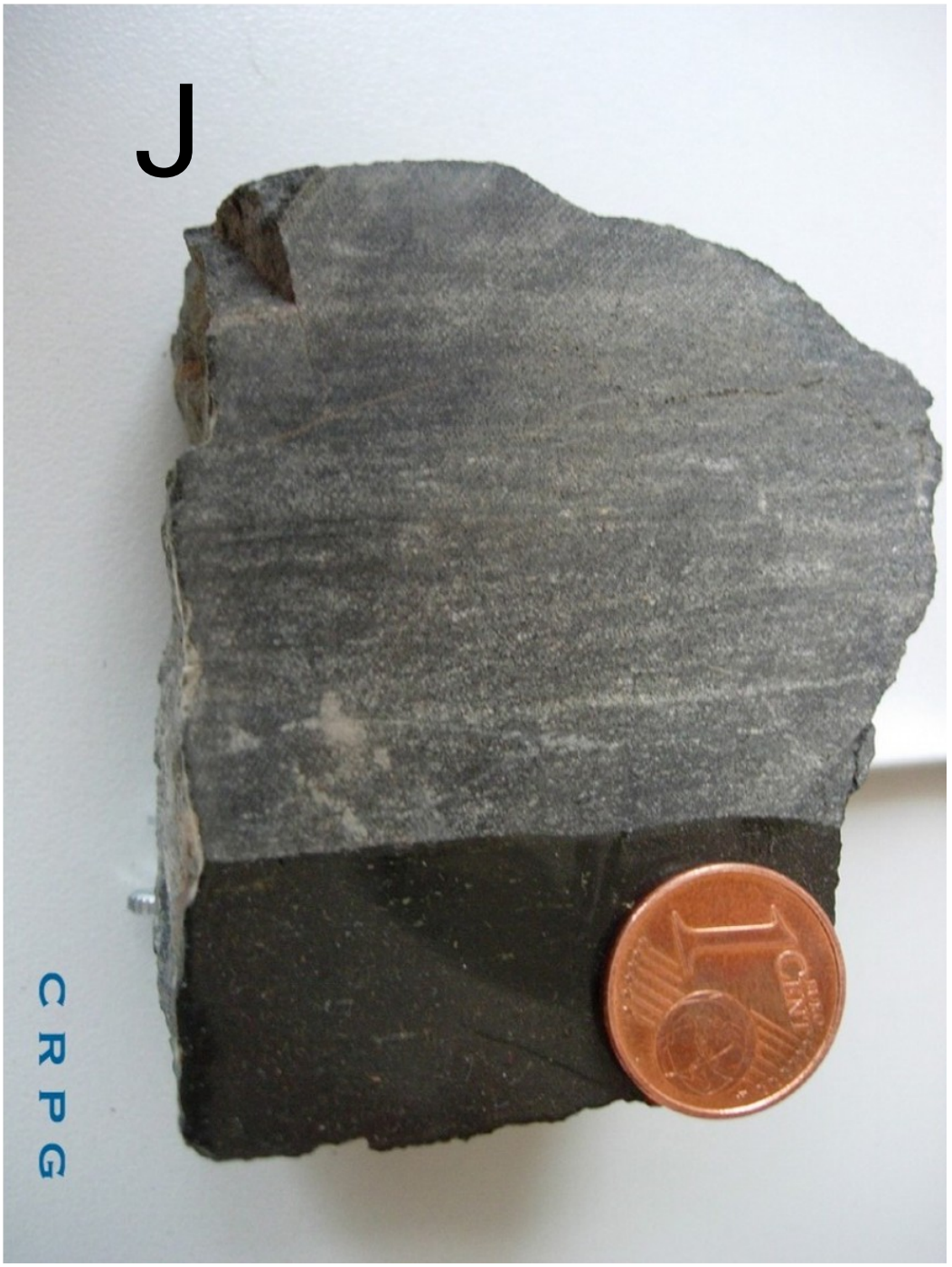
J
CRPG

CRPG

K
plagioclase
amphibole
CRPG

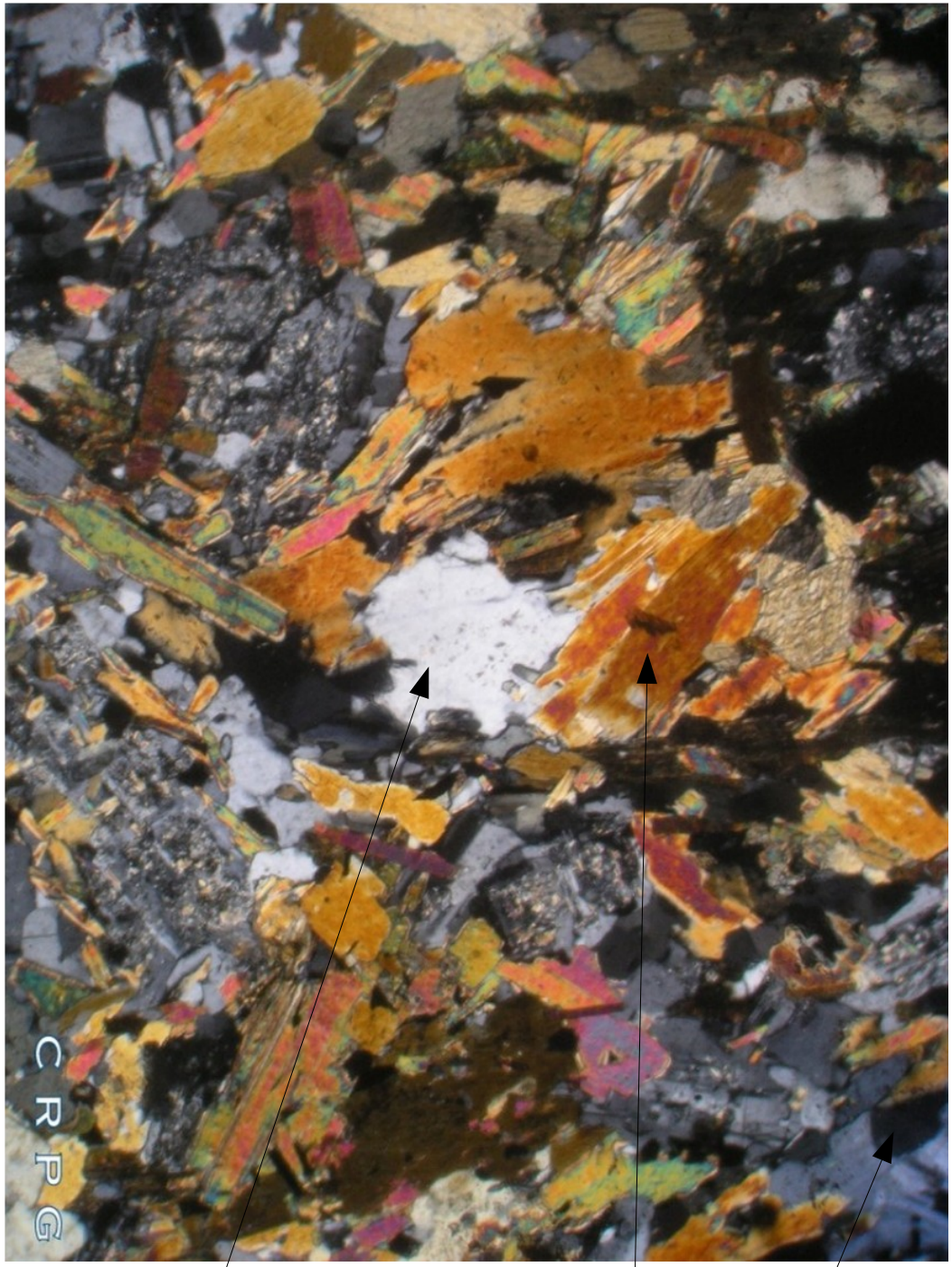

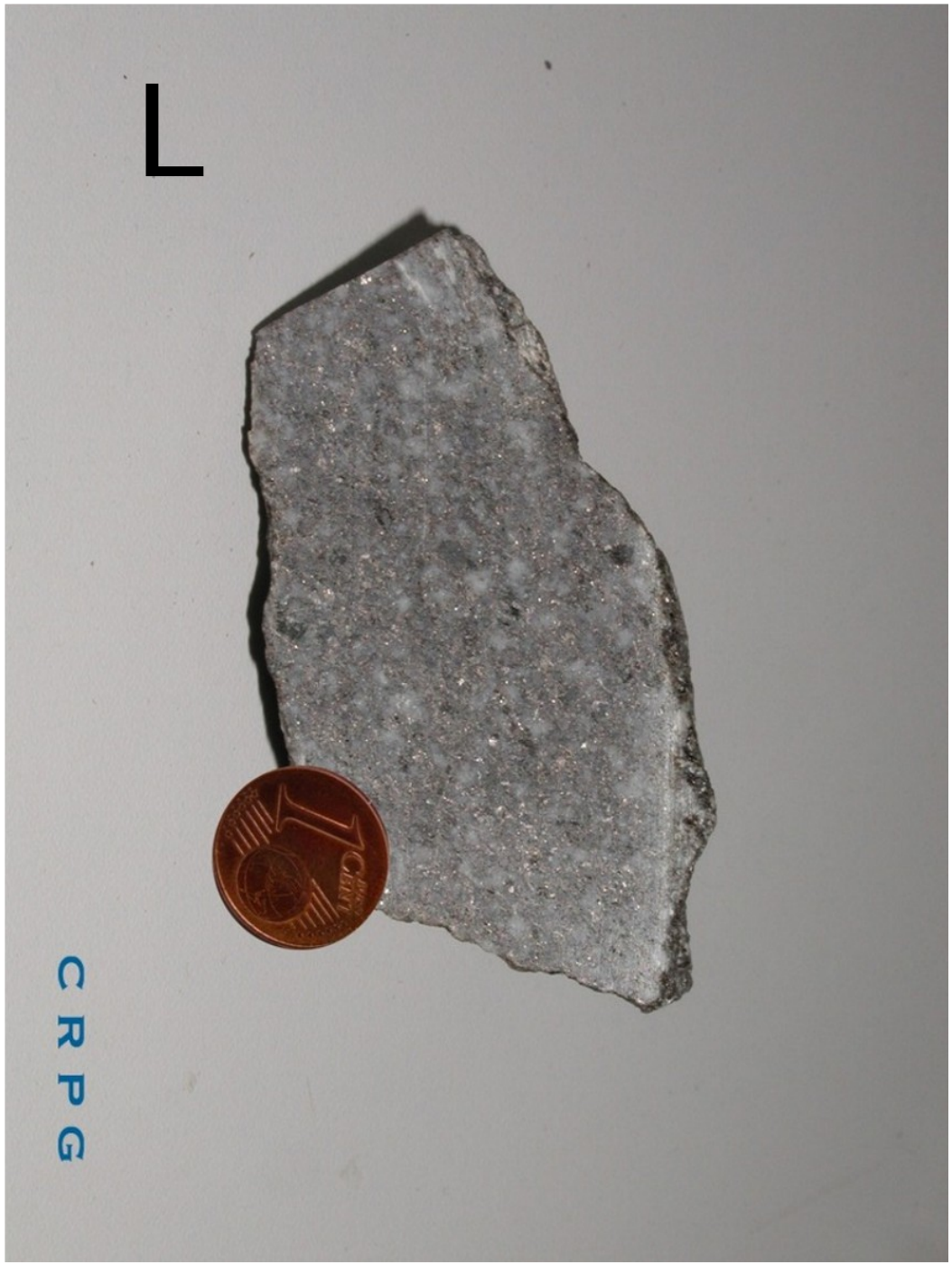

Plagioclase Biotite Amphibole

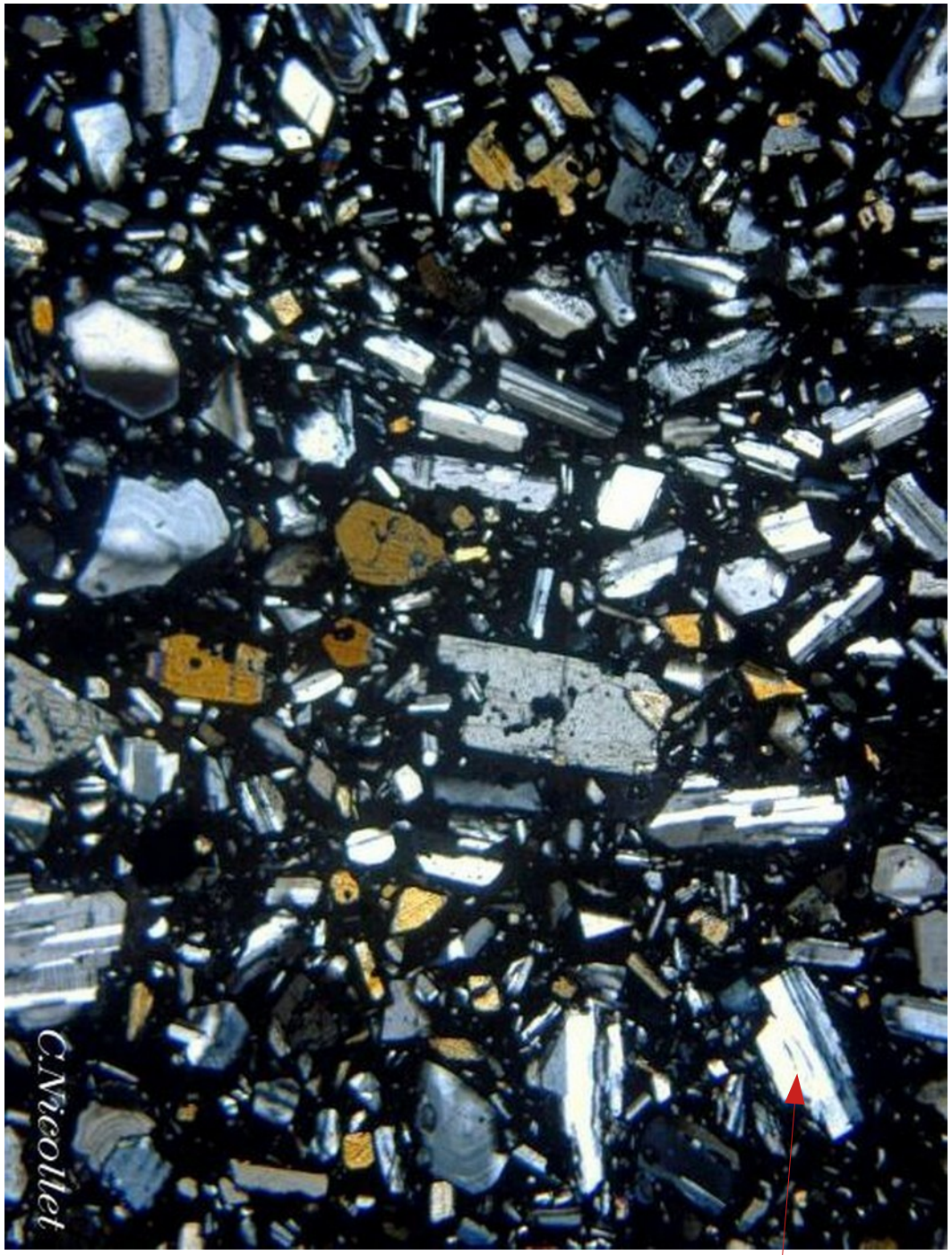

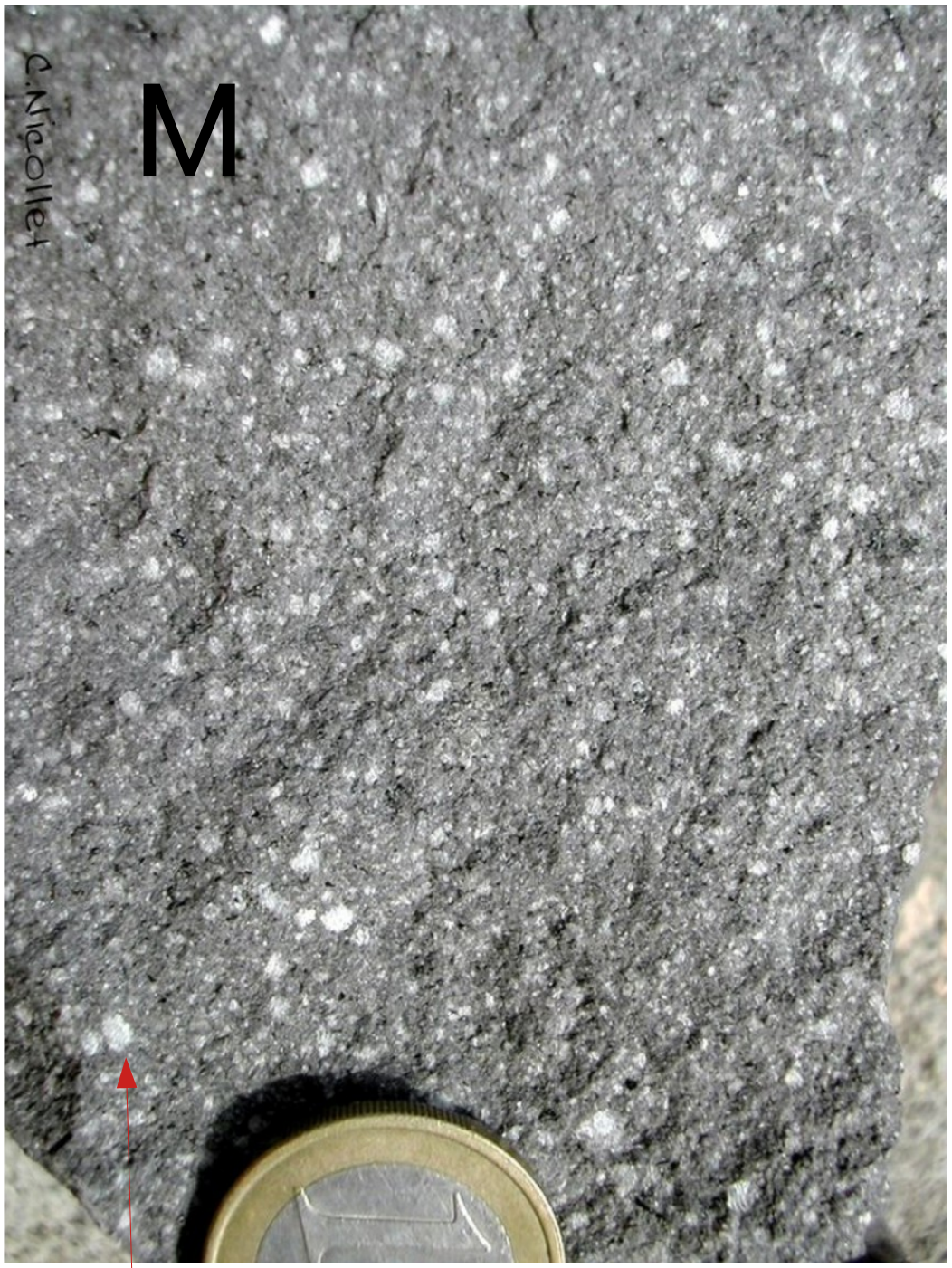

plagioclase

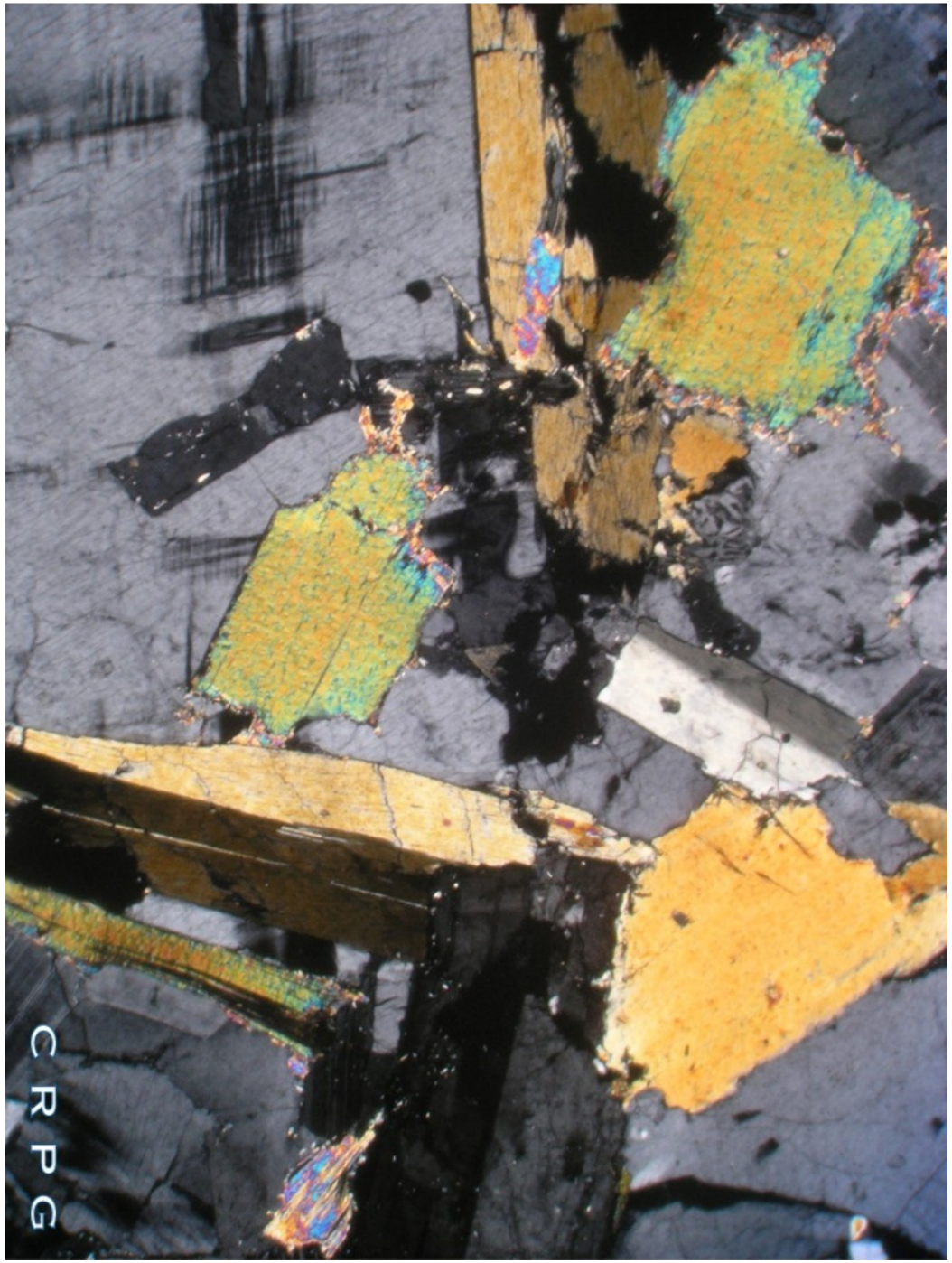

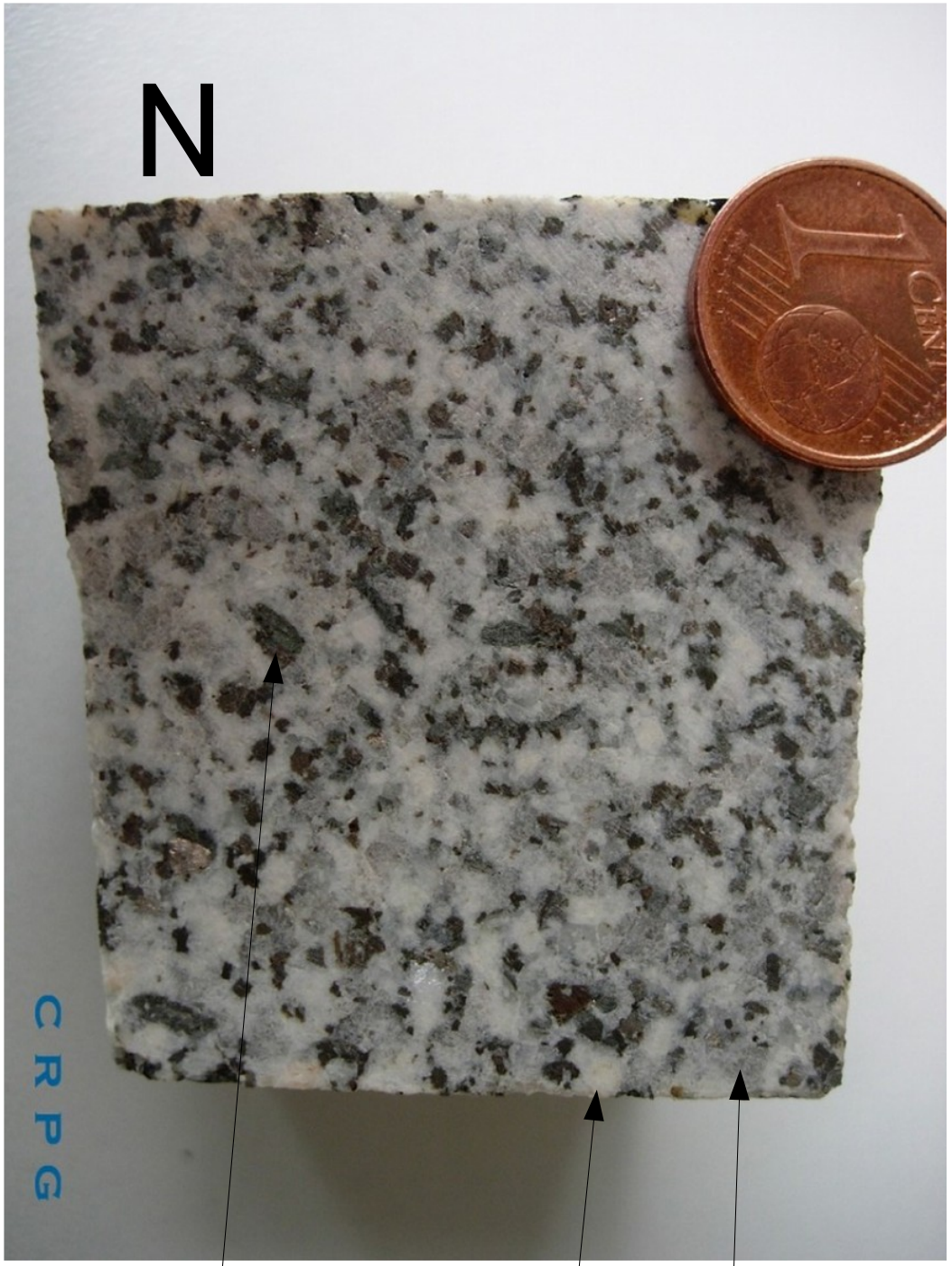

Amphibole (noir) plagioclase (blanc) 1(gris)

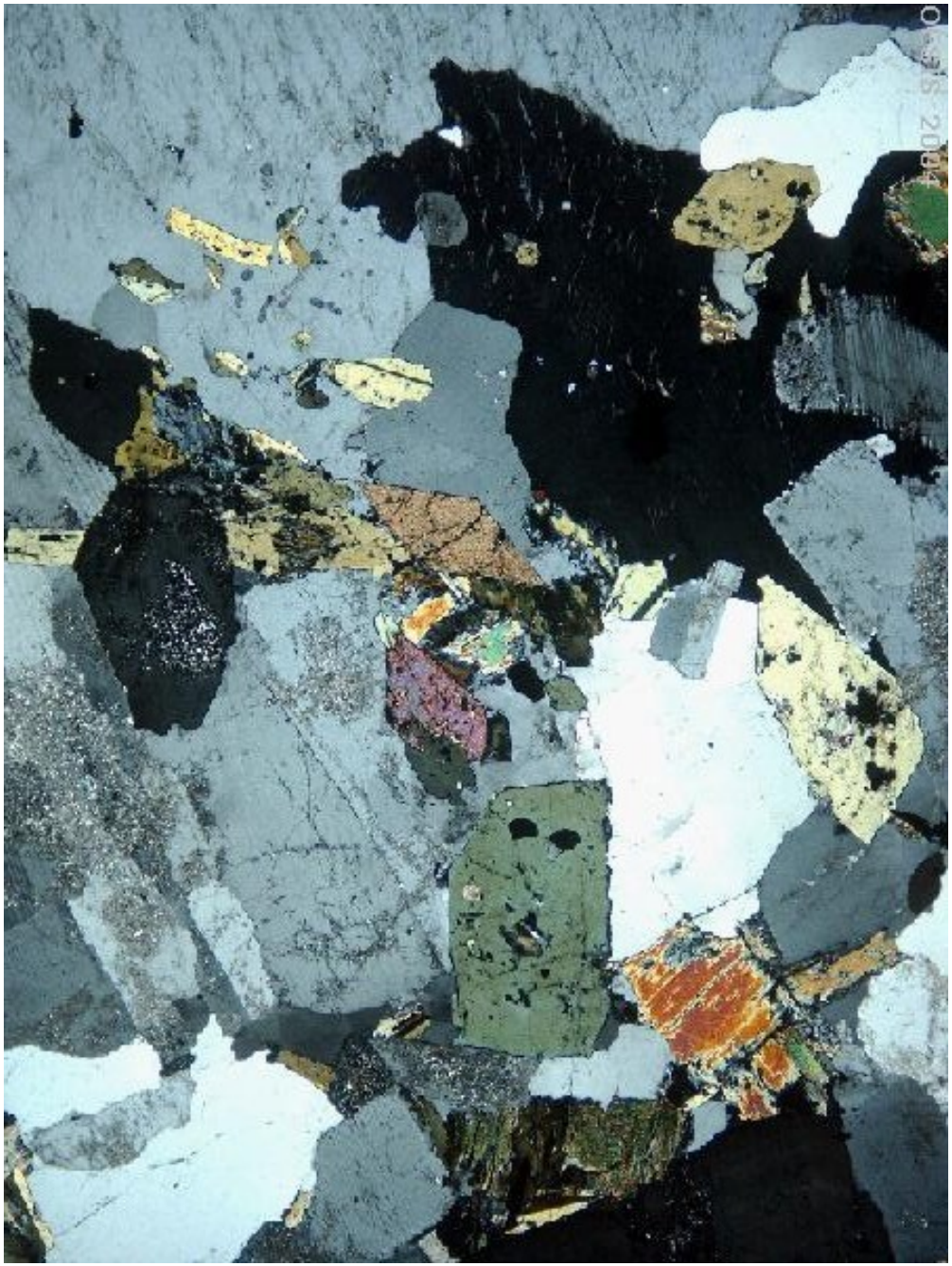

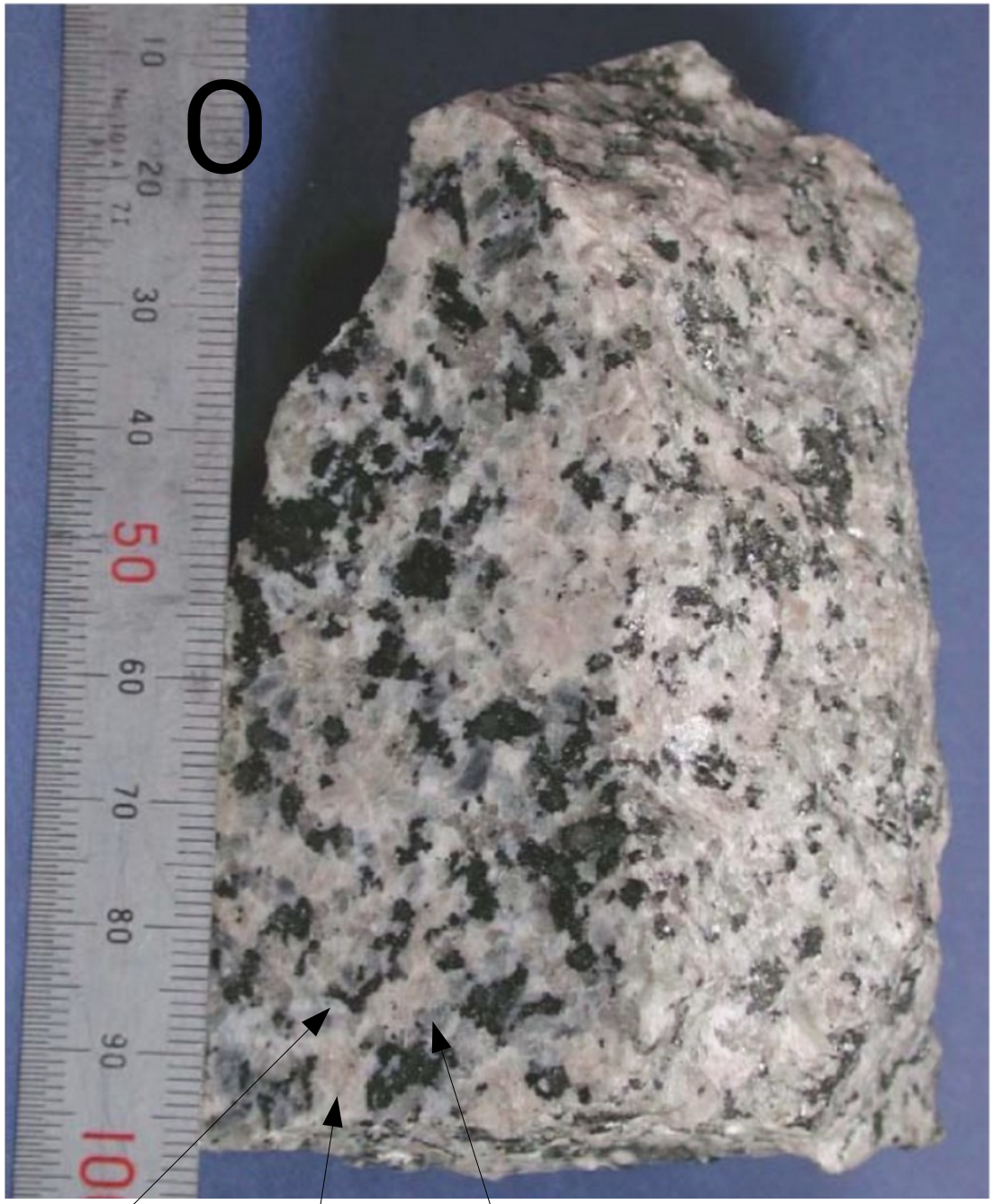
0
1(noir)
2 (rose clair)
3 (gris)

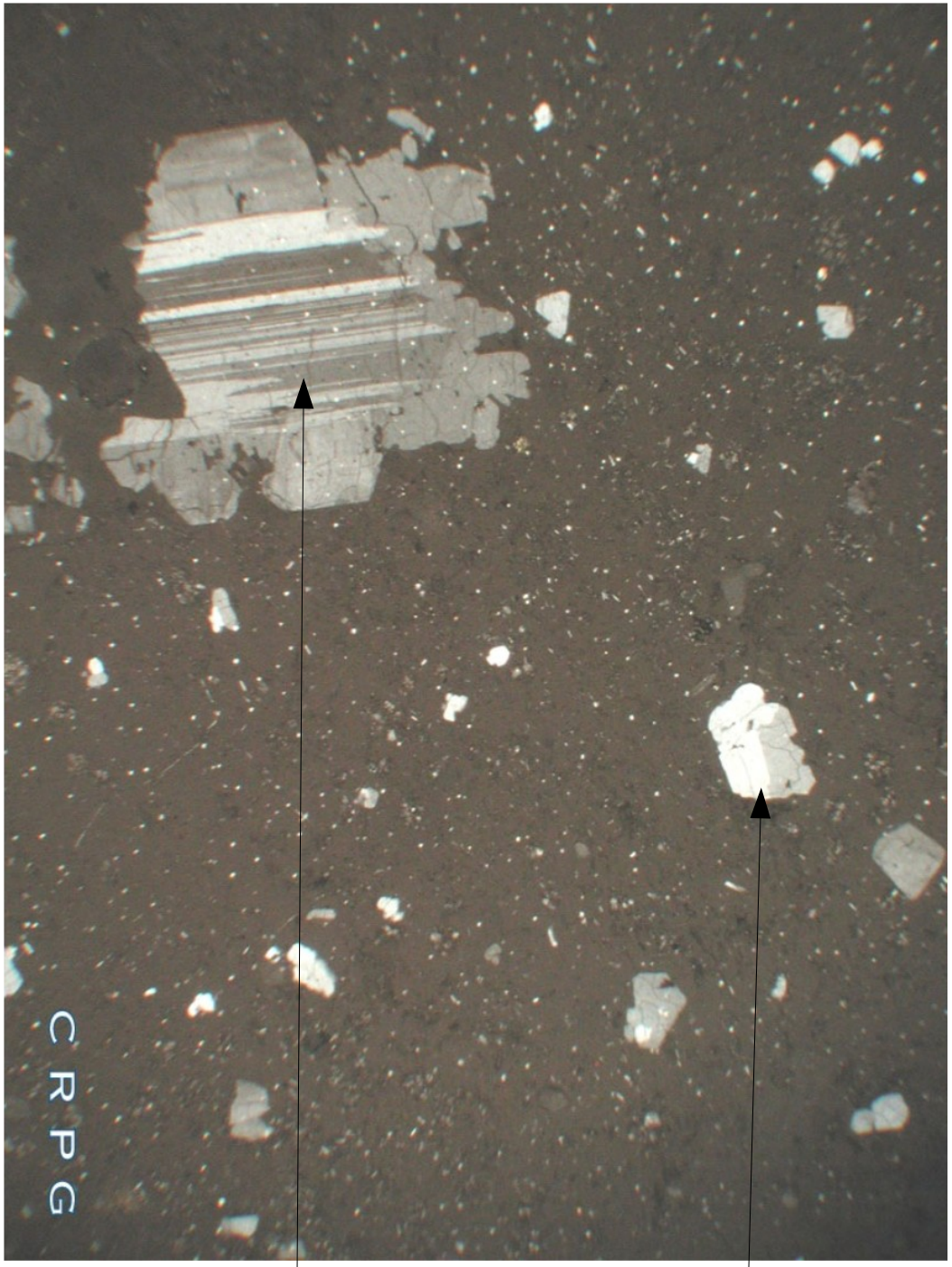

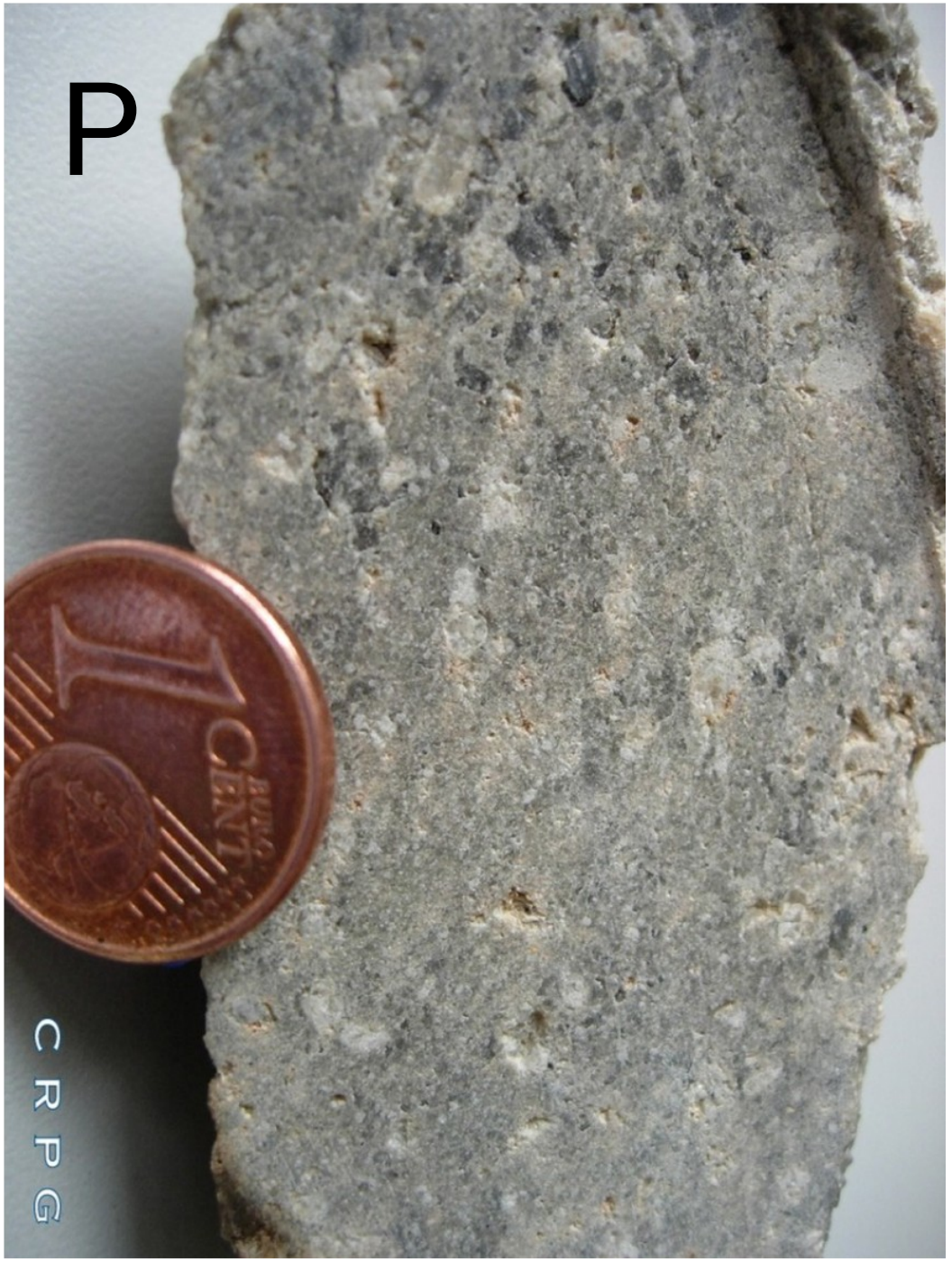

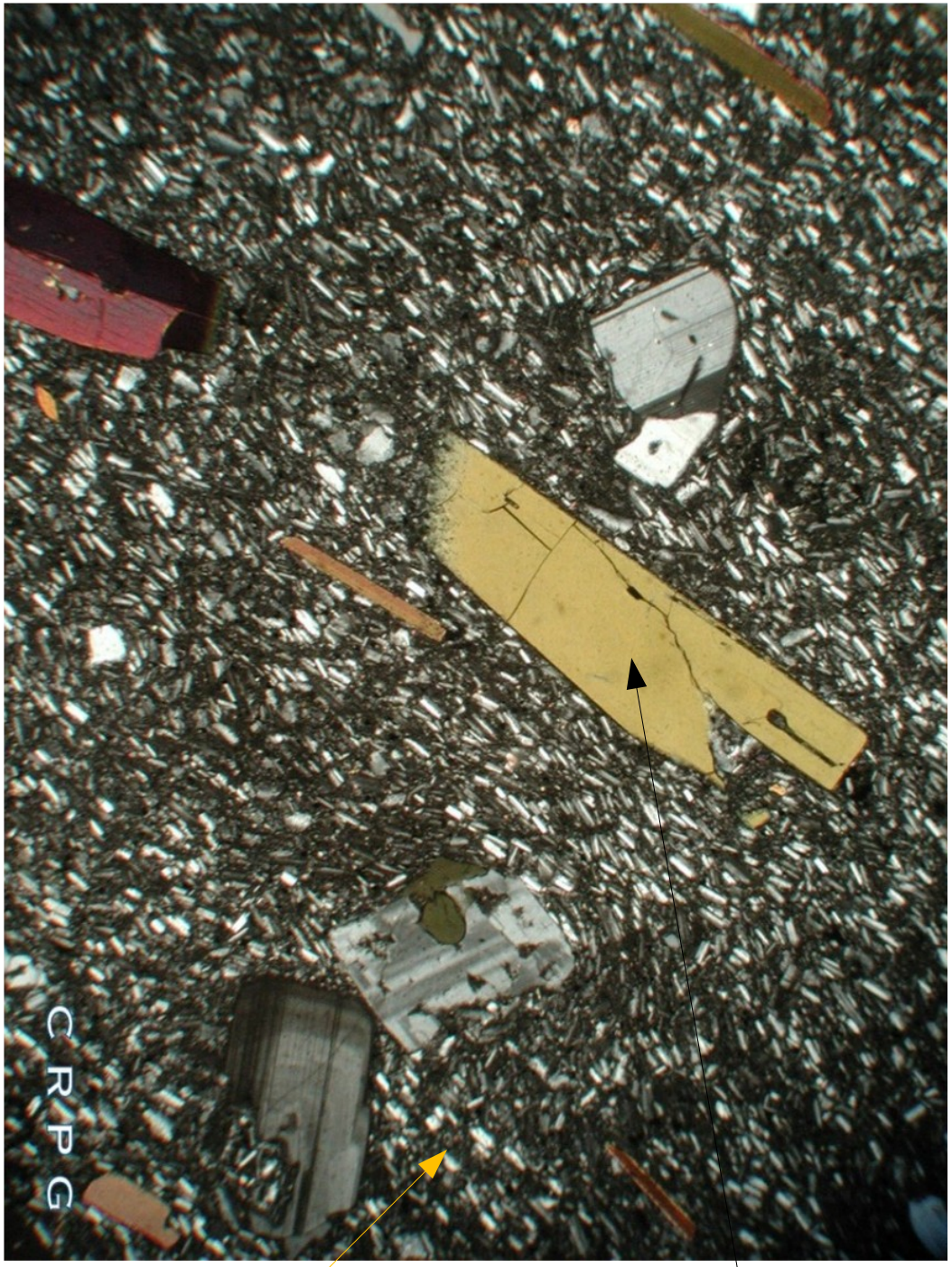

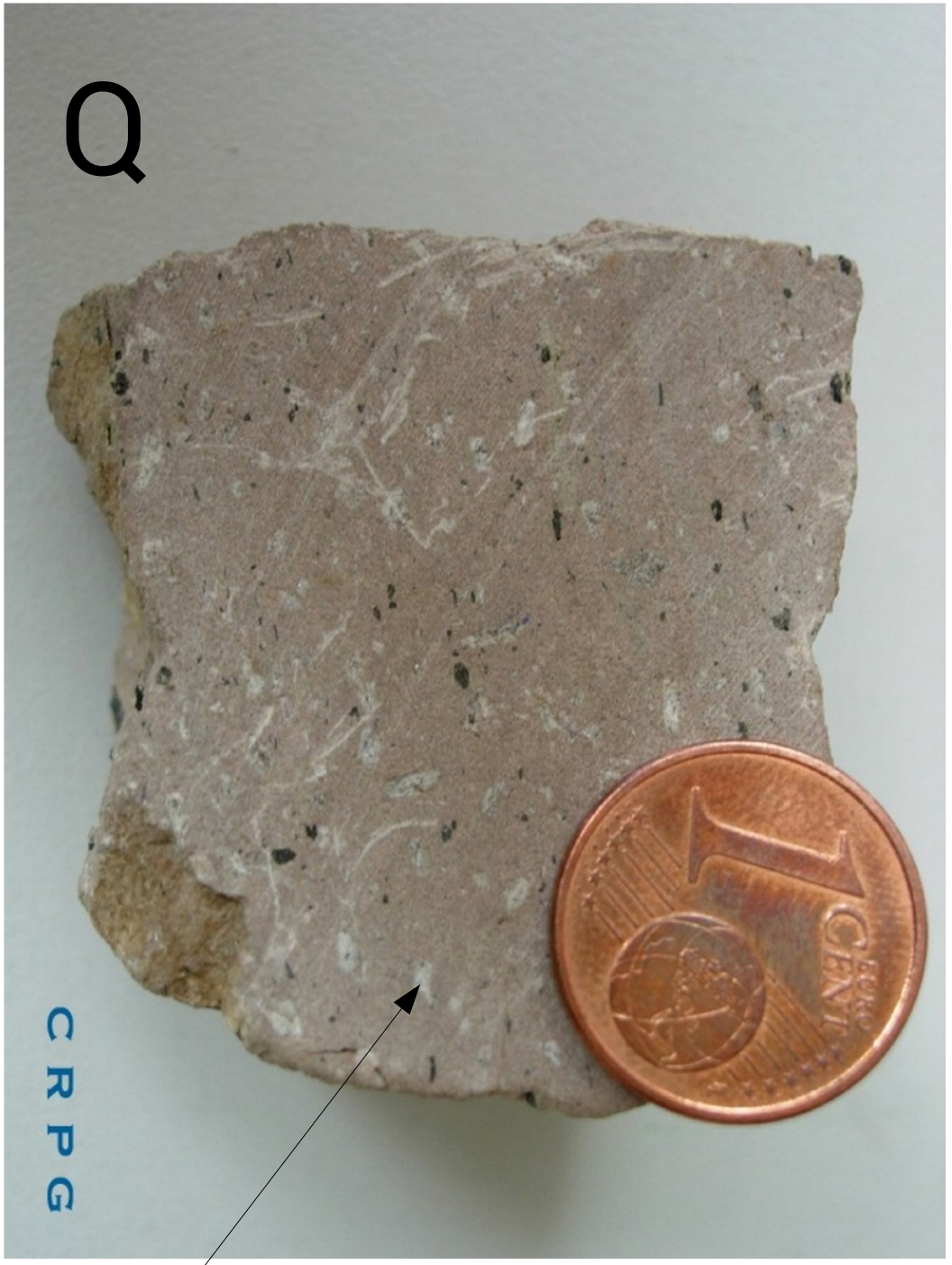

Plagioclase

Feldspath alcalin

1 (Baguettes blanches)

Feldspath alcalin

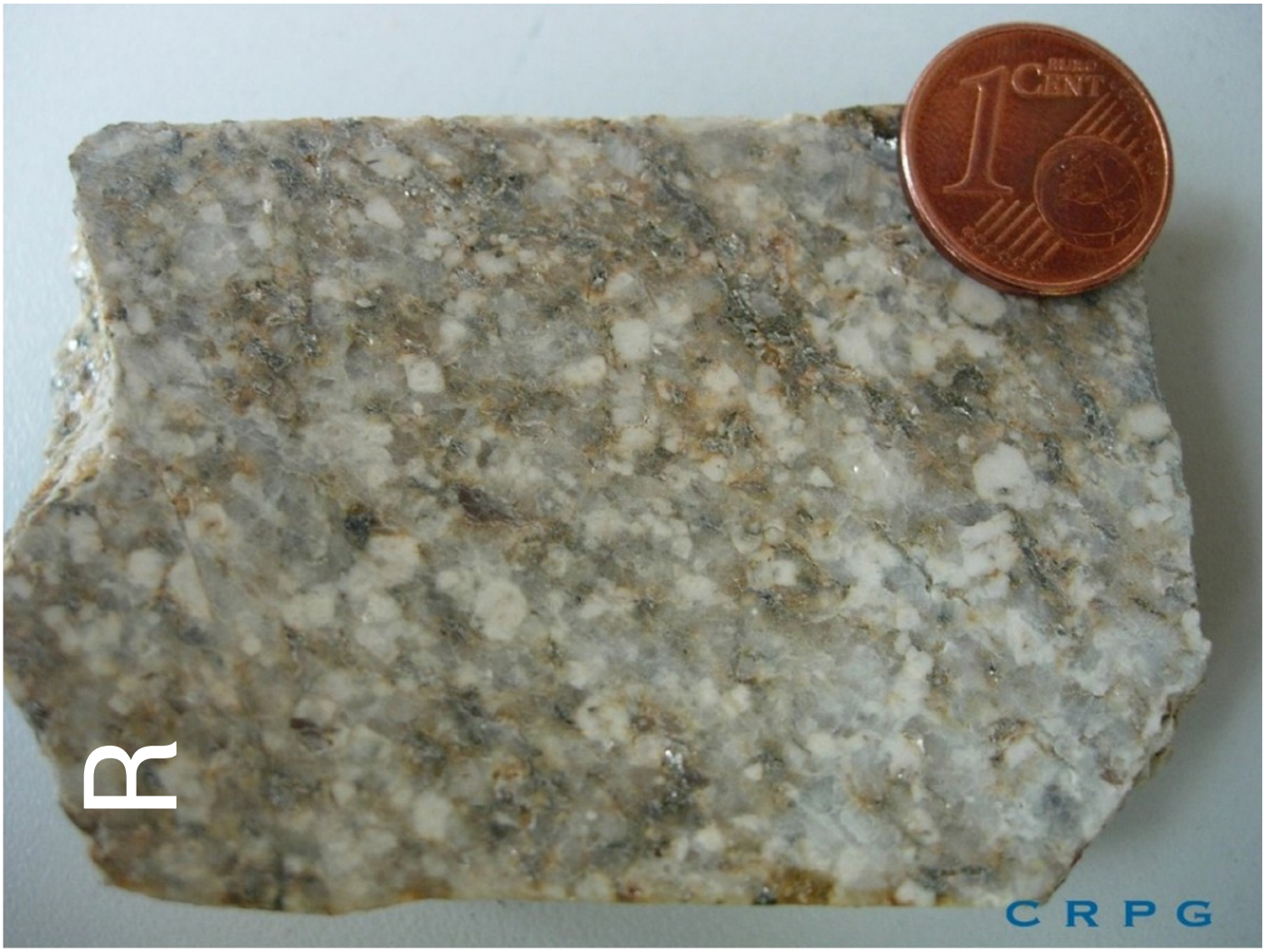
R
CRPG

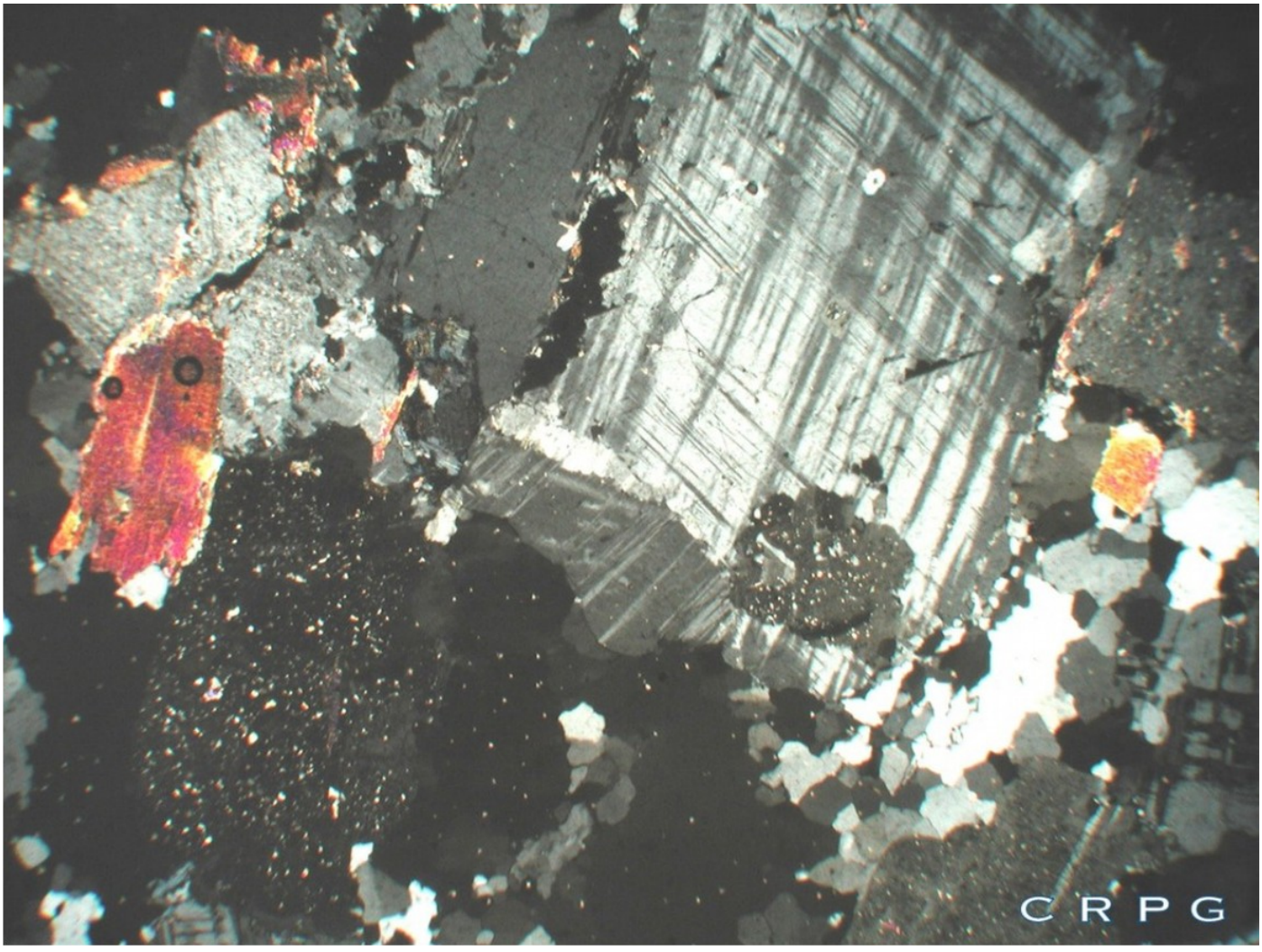
CRPG

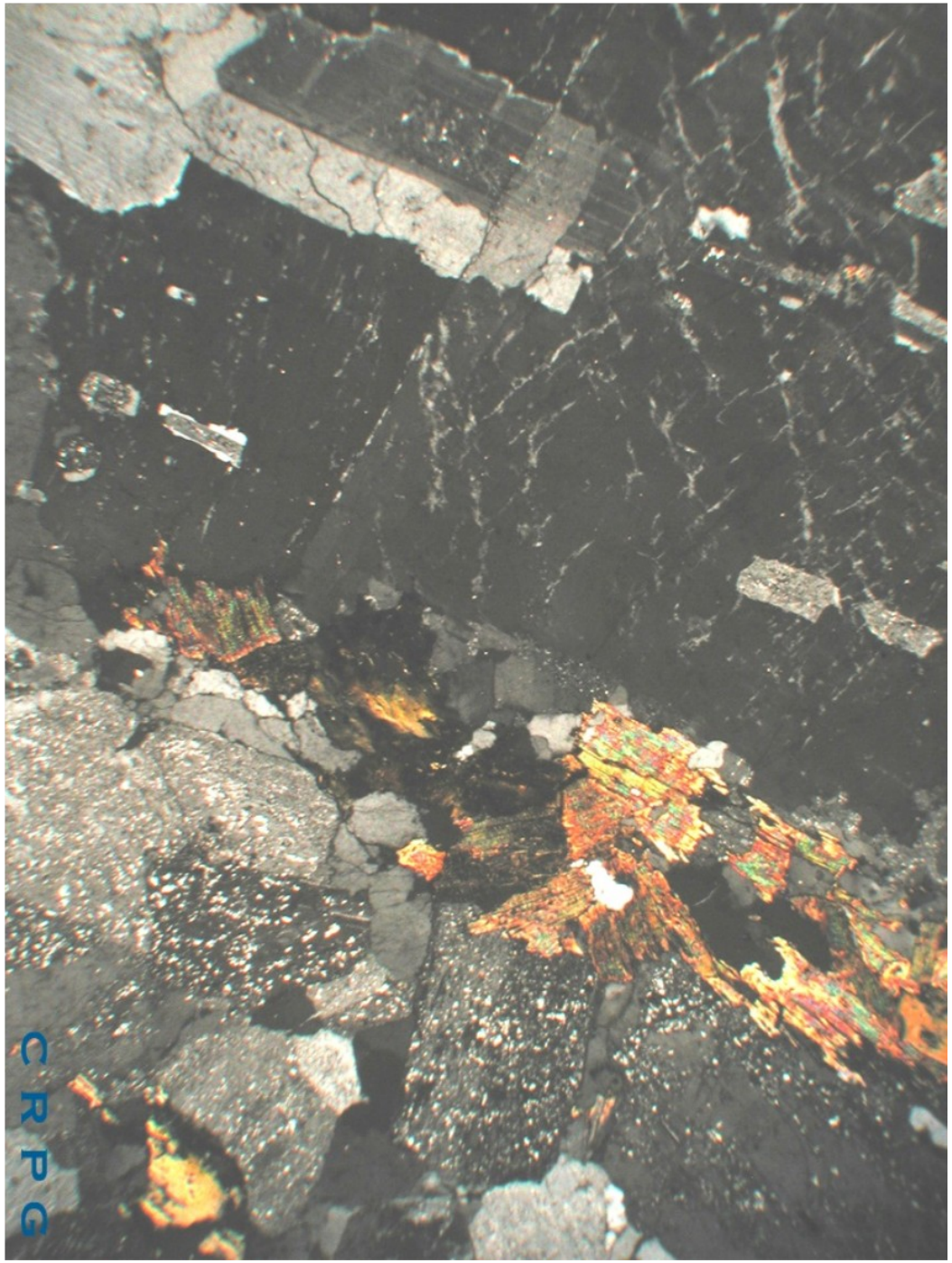

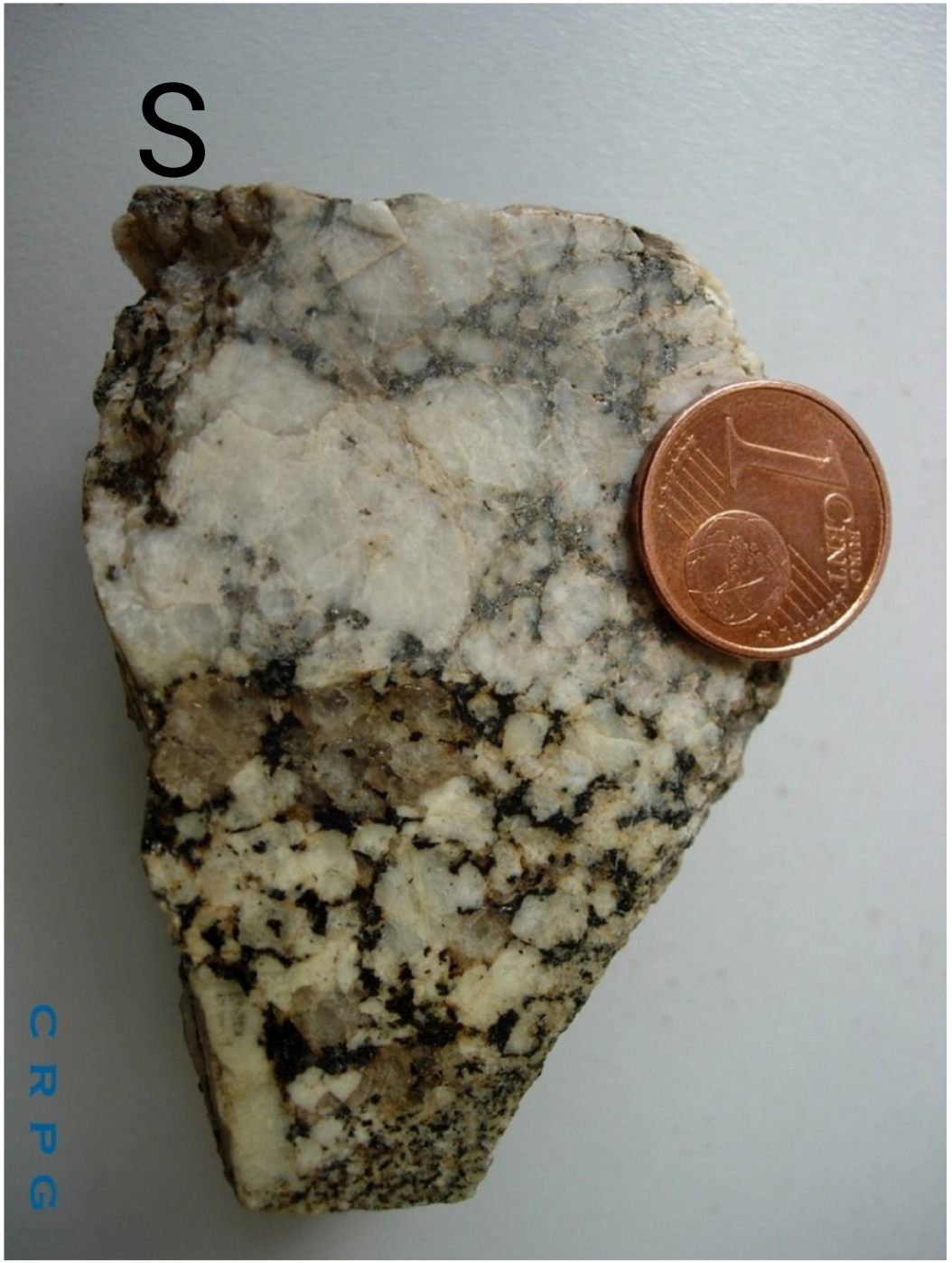

Granite calco-alcalin

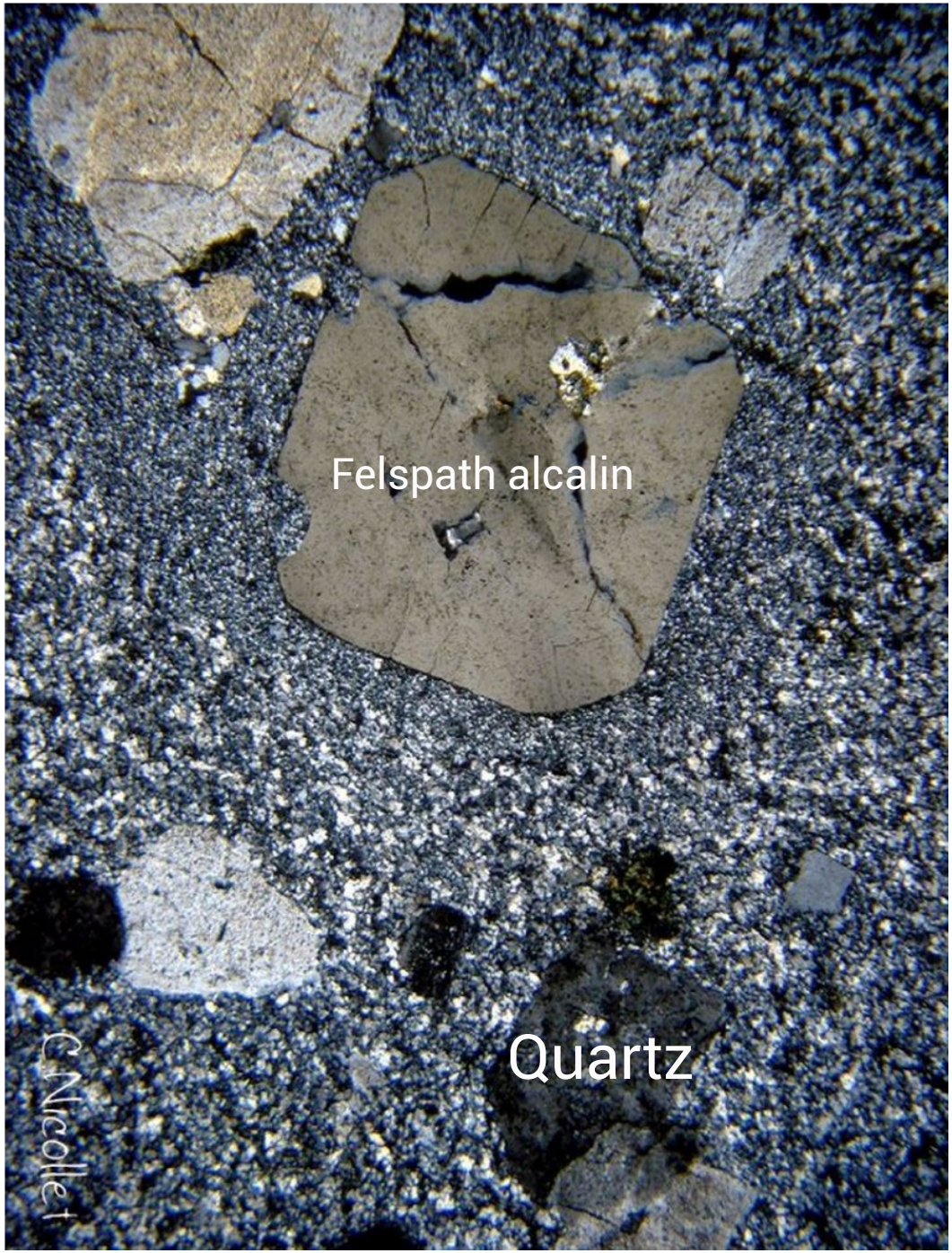
Felspath alcalin
Quartz
C Nicolle +

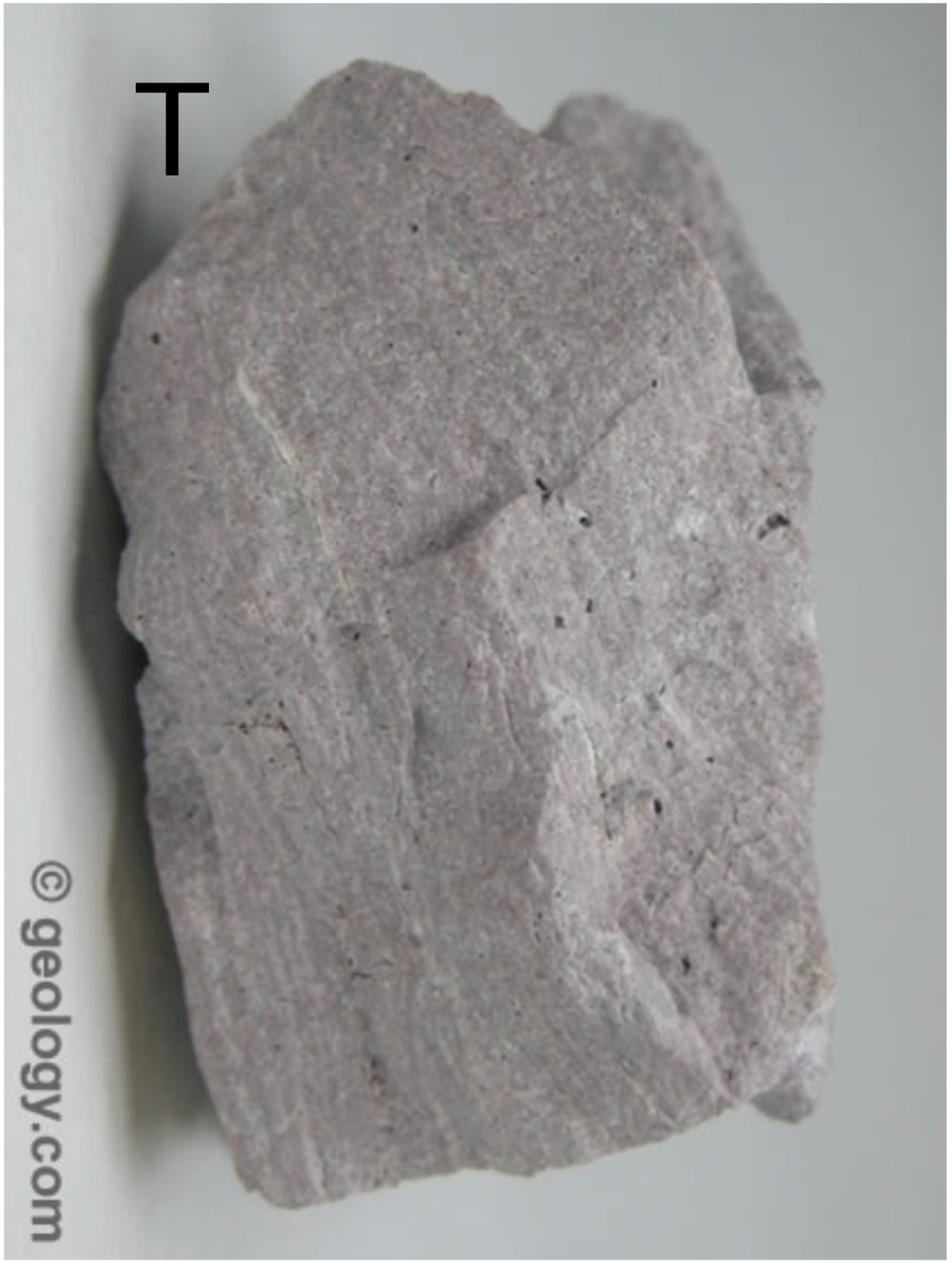
T
© geology.com

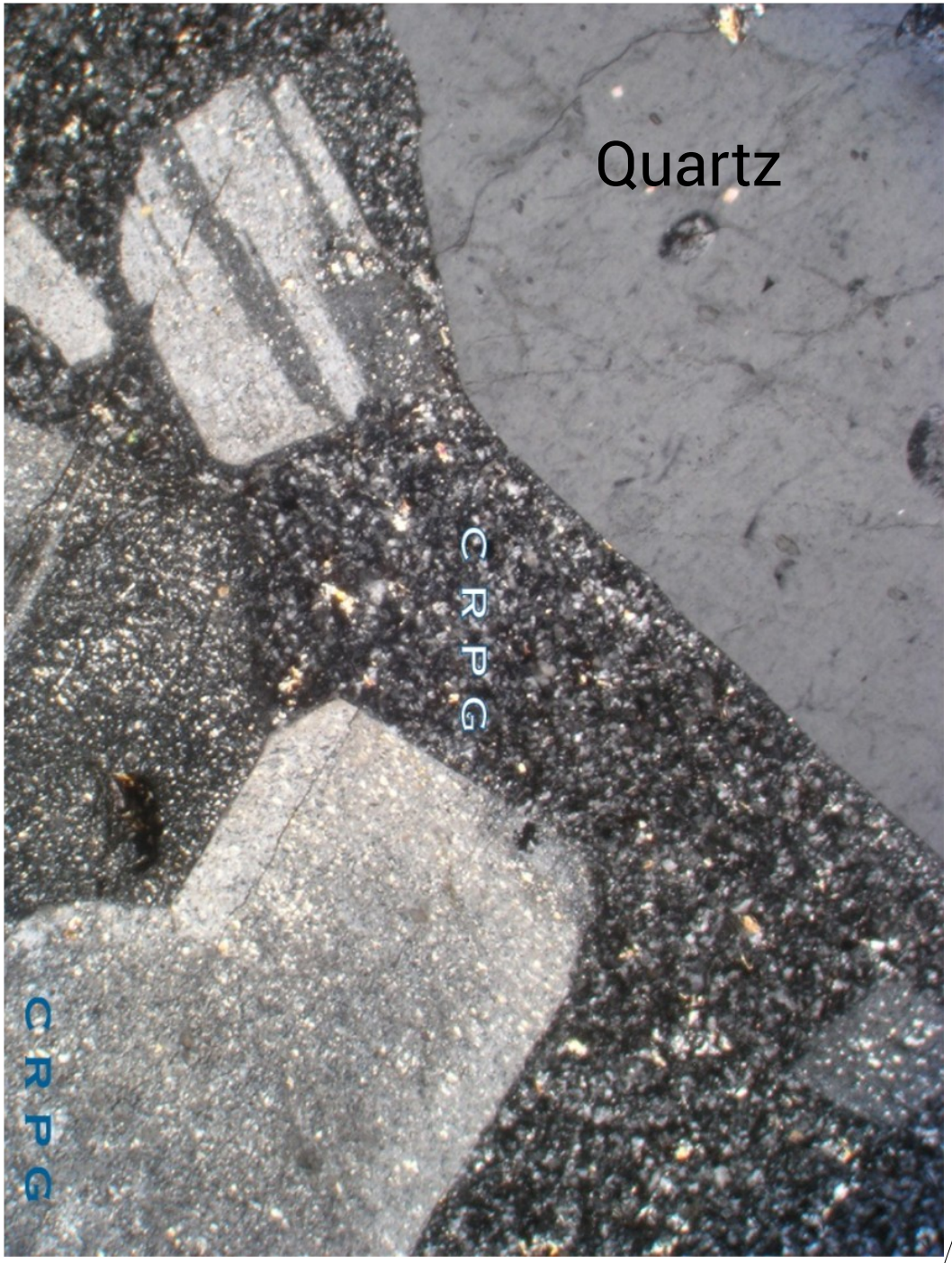

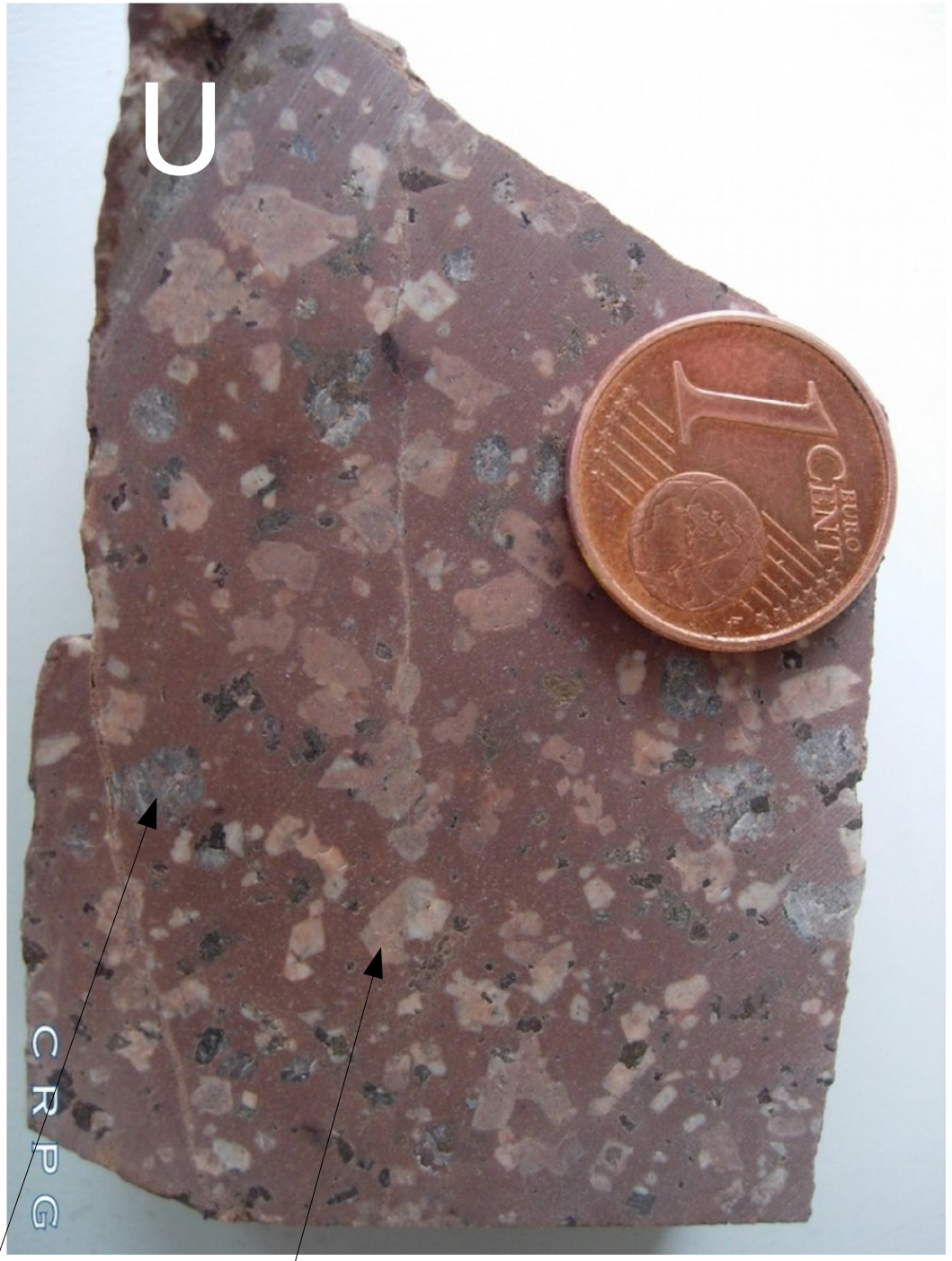

1

2