ECG2 - US Elections 2024 – maps and statistics

Look at these maps and figures carefully, and ***answer the questions in writing****:*

(All documents taken from www.bbc.com)

1.

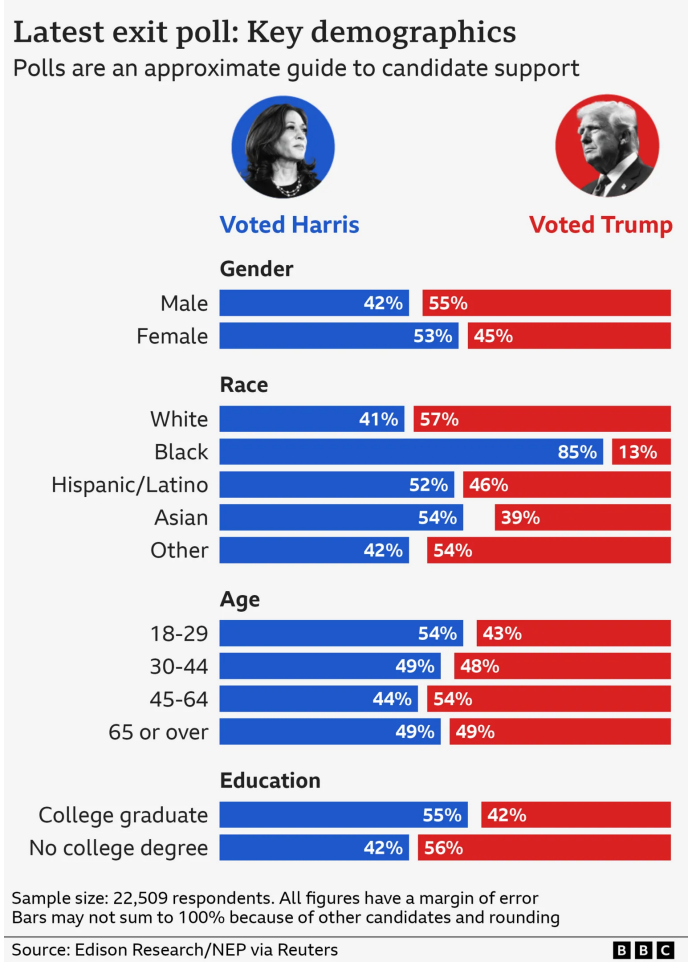

Election demographics

What do these demographic figures tell us about why Trump won this election?

Black vote: 13% (2024) v. 8% (2023)

Latino vote: 46% (2024) v. 32% (2023)

2. **Election results**

a. Electoral college votes / Popular vote

What do these electoral votes tell us about why trump won this election?

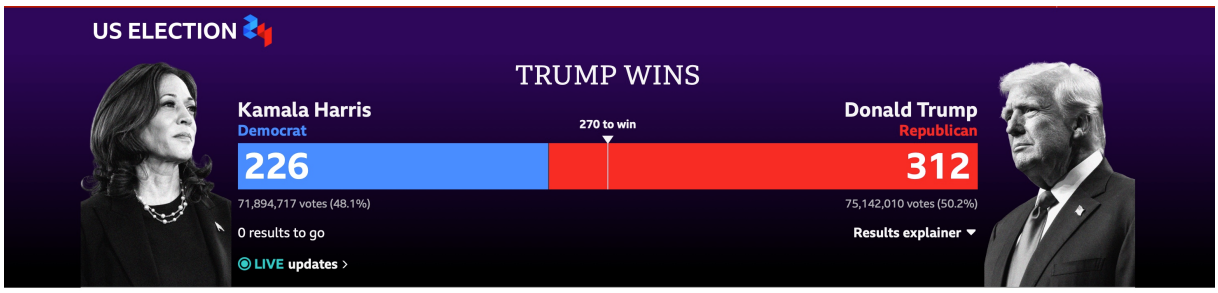

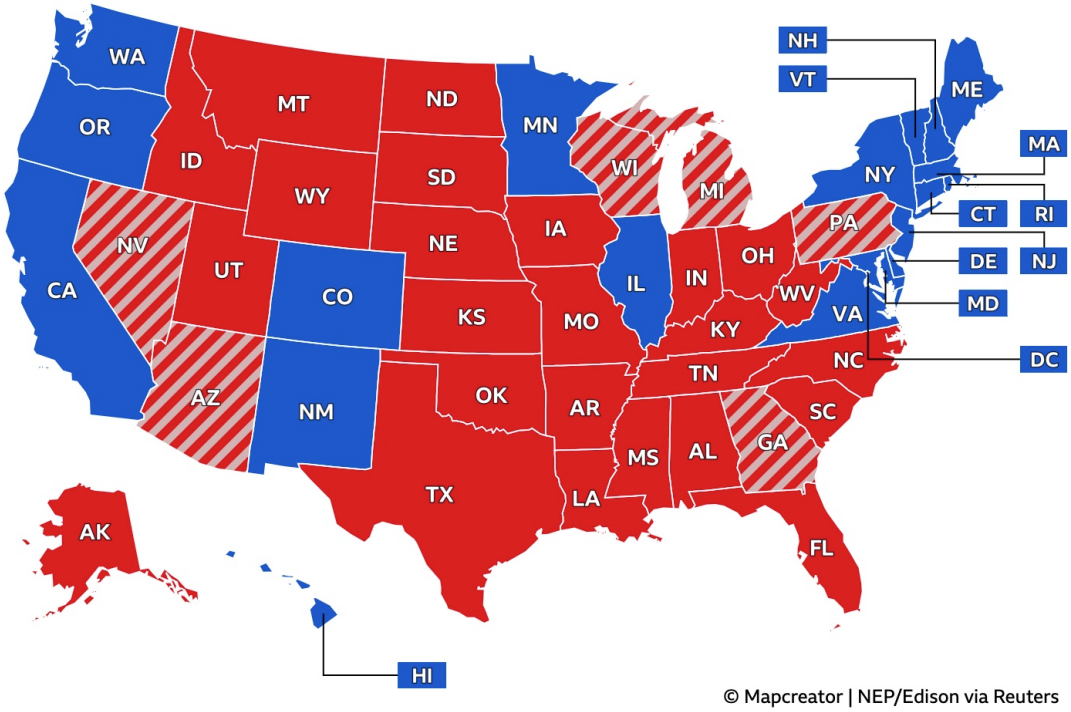

© Mapcreator | NEP/Edison via Reuters

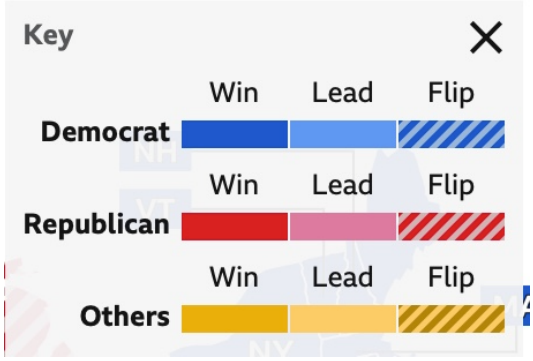

Flip = a state « flipped » (= changed / switched) from one political party in the previous election to the other one in this election.

Popular vote : (*so far → not all votes have been counted yet)*

Trump : 50.2% (74,989,915 votes) **Harris** : 48.1% (71,794,548 votes)

b.

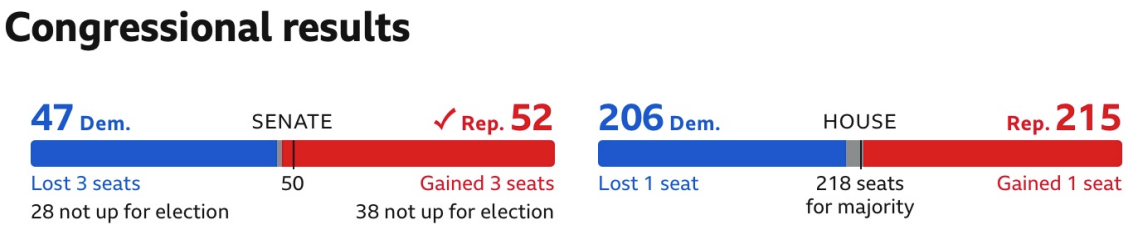

Congressional elections

What do these congressional results say about trump's capacity to govern and implement his own policies?

(House of Representatives results haven't been finalized yet)

3. **Personal expression**

Briefly explain whether you were surprised by the results and why (or why not).